Welches Bild gehört zum Bruch?

Brüche

Aufgabe 1

1.

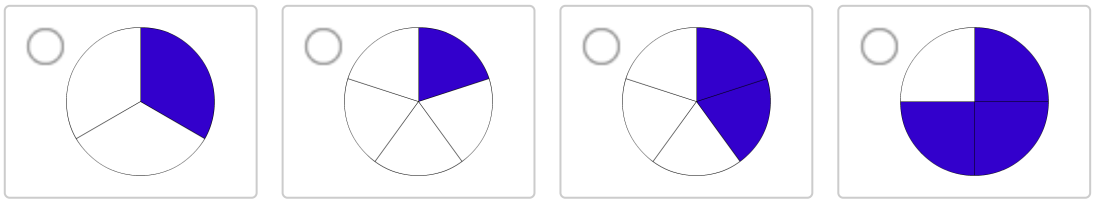

$\frac{1}{5}$ =

2.

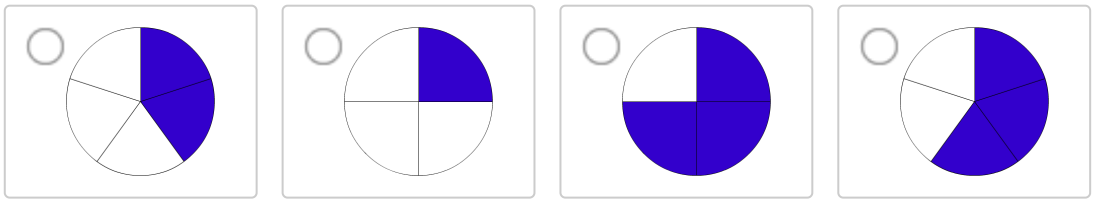

$\frac{1}{4}$ =

3.

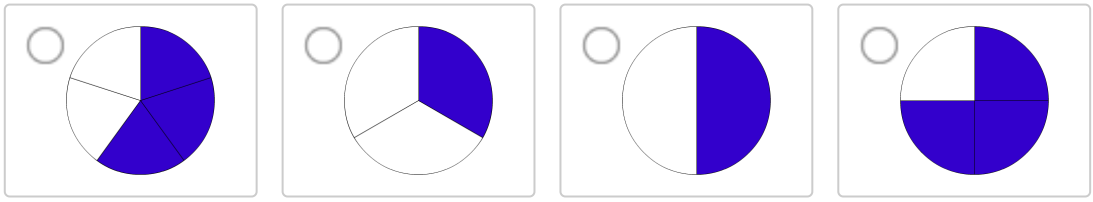

$\frac{1}{3}$ =

4.

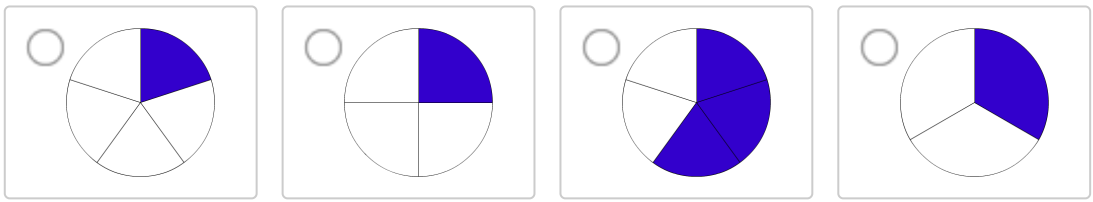

$\frac{1}{5}$ =

5.

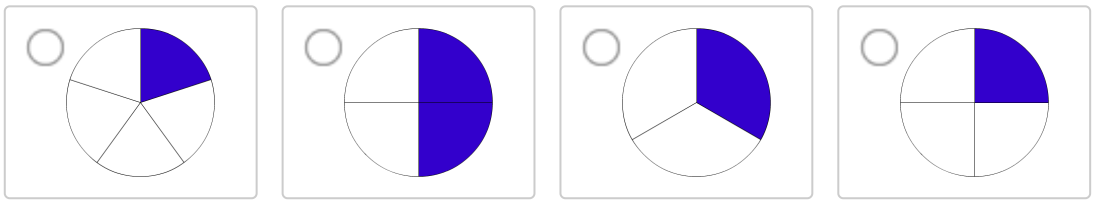

$\frac{1}{5}$ =

6.

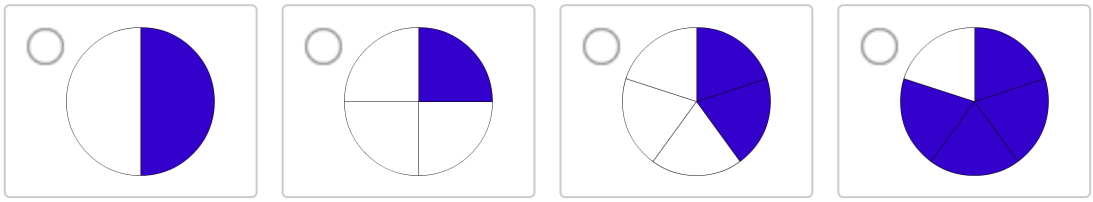

$\frac{1}{4}$ =

Aufgabe 1

1.

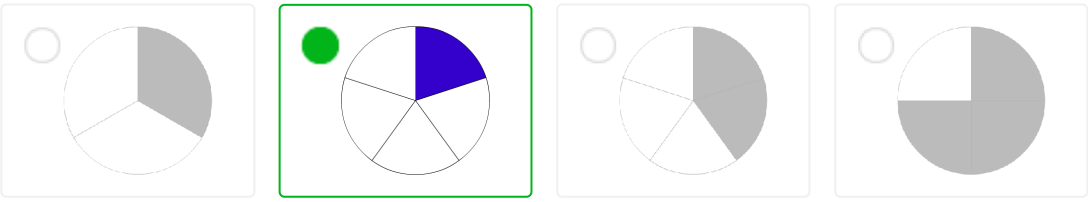

$\frac{1}{5}$ =

2.

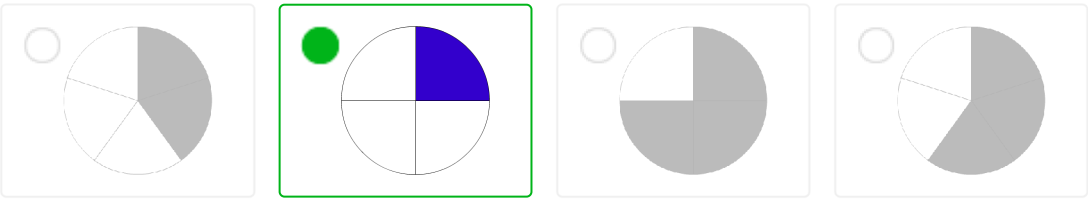

$\frac{1}{4}$ =

3.

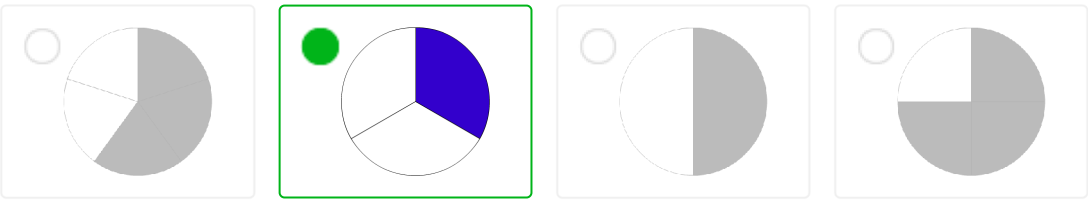

$\frac{1}{3}$ =

4.

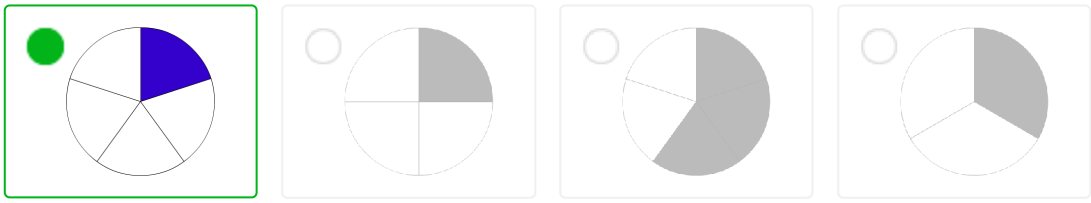

$\frac{1}{5}$ =

5.

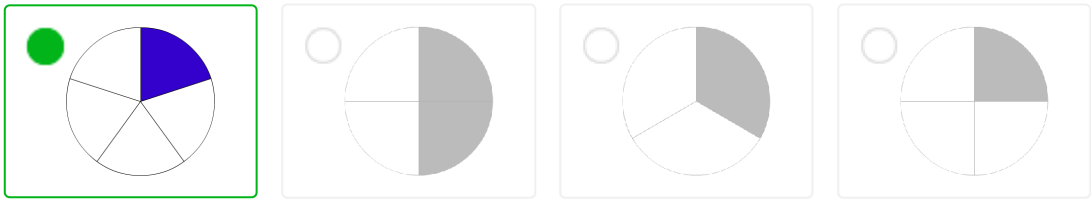

$\frac{1}{5}$ =

6.

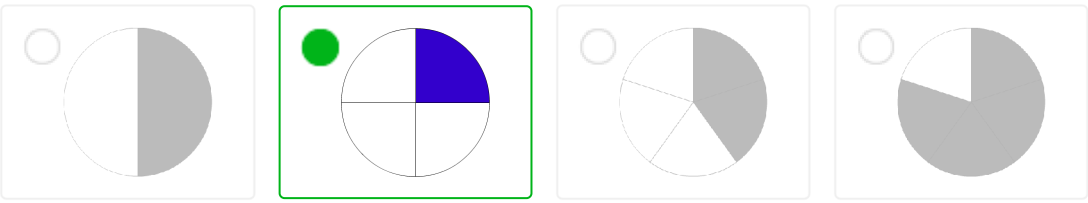

$\frac{1}{4}$ =