Welche Uhr passt zur digitalen Zeitangabe? (ganze und halbe Stunden)

Die Zeit

Aufgabe 1

1.

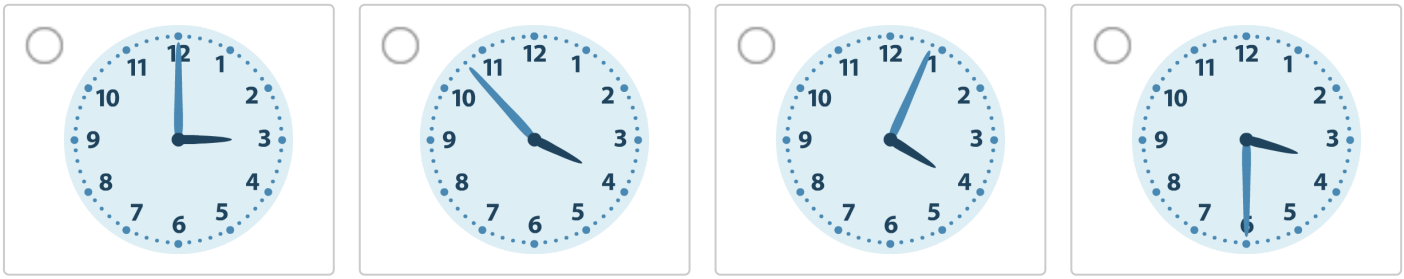

Welche Uhr zeigt 3:30?

2.

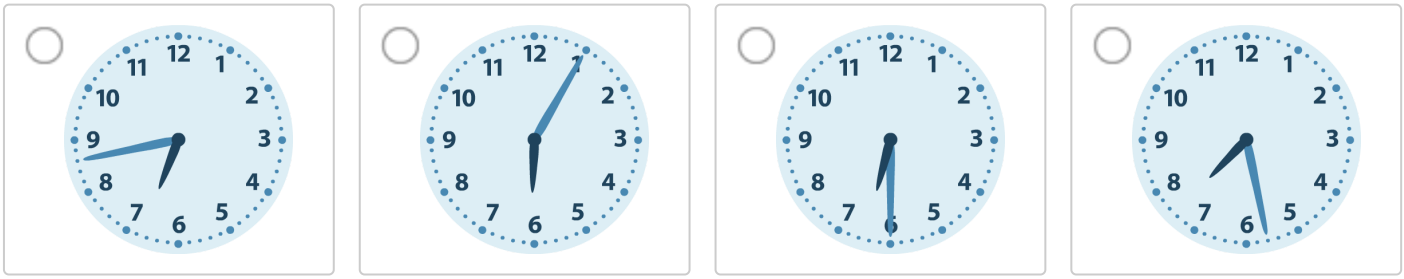

Welche Uhr zeigt 6:30?

3.

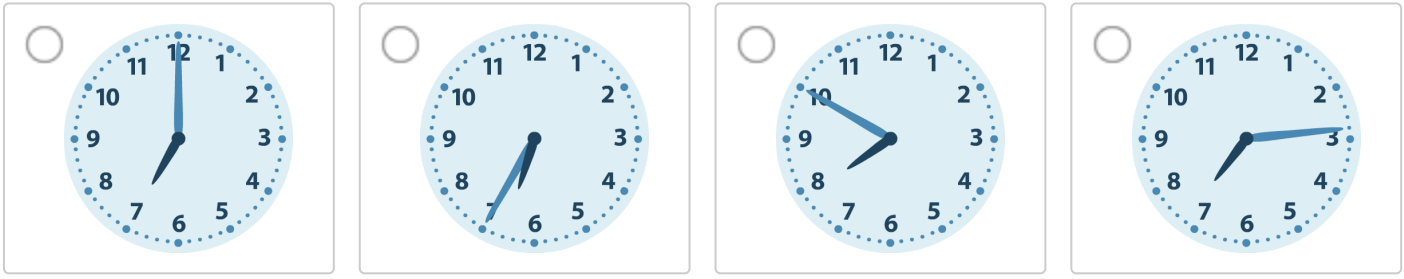

Welche Uhr zeigt 7:00?

4.

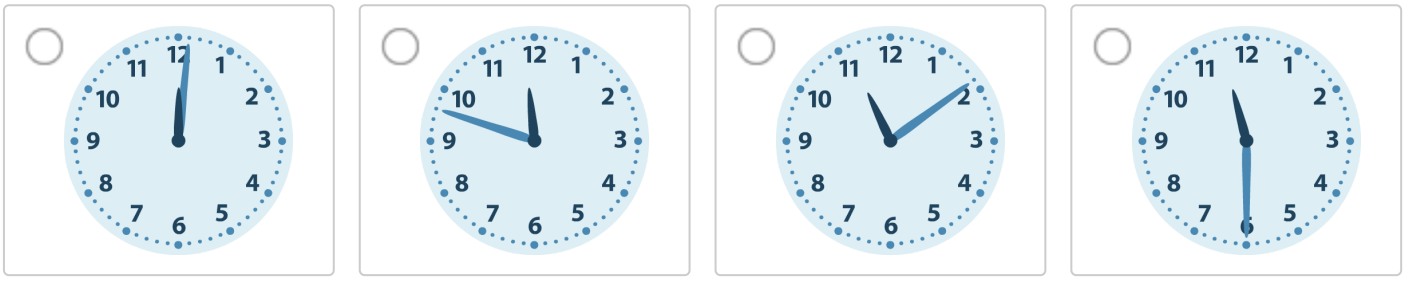

Welche Uhr zeigt 11:30?

Welche Uhr passt zur digitalen Zeitangabe? (ganze und halbe Stunden) | ANTWORTEN

Die Zeit

Aufgabe 1

1.

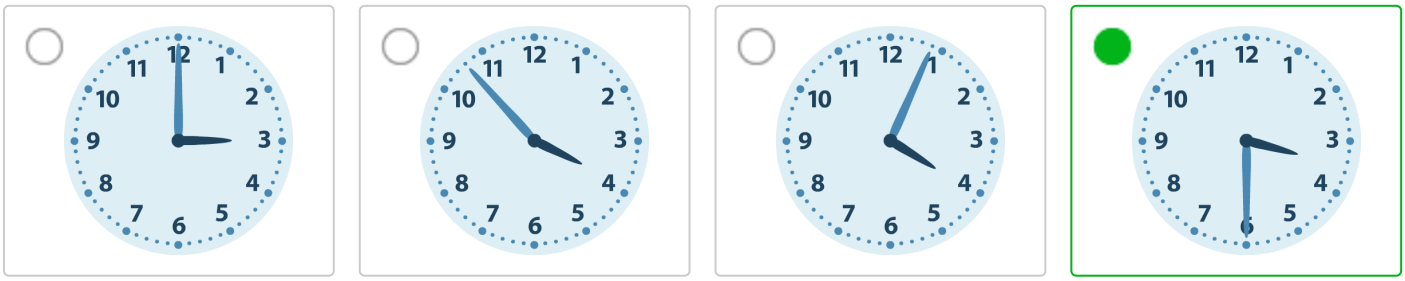

Welche Uhr zeigt 3:30?

2.

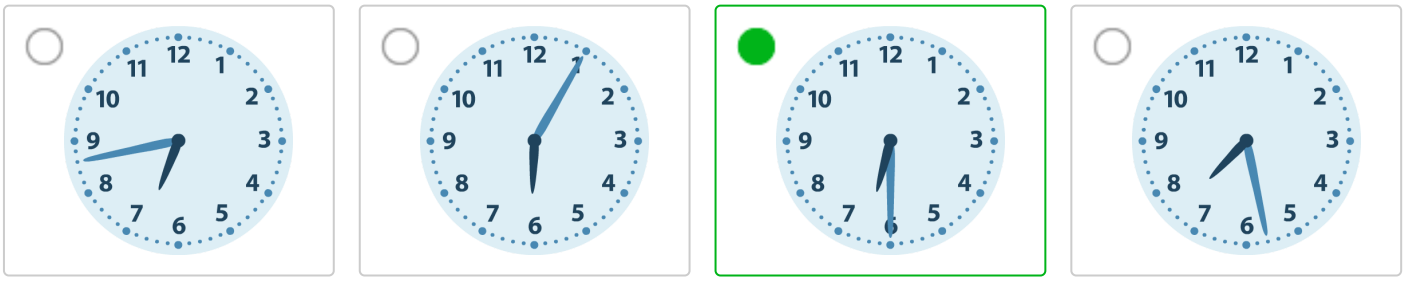

Welche Uhr zeigt 6:30?

3.

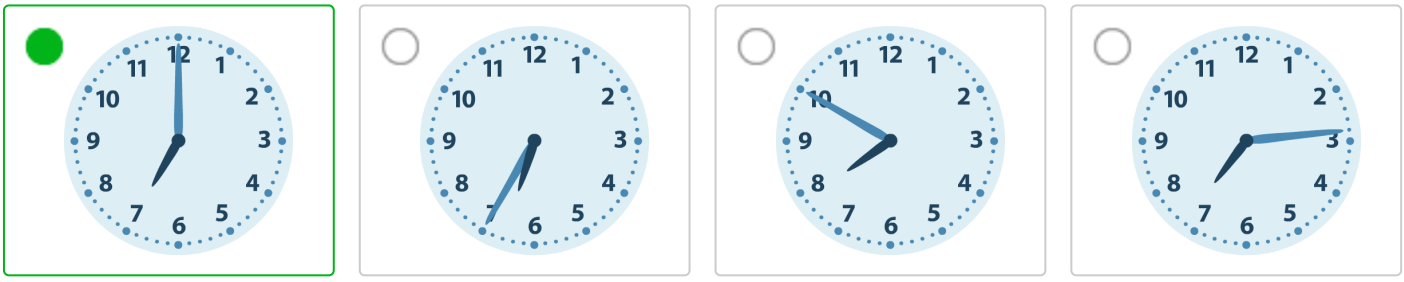

Welche Uhr zeigt 7:00?

4.

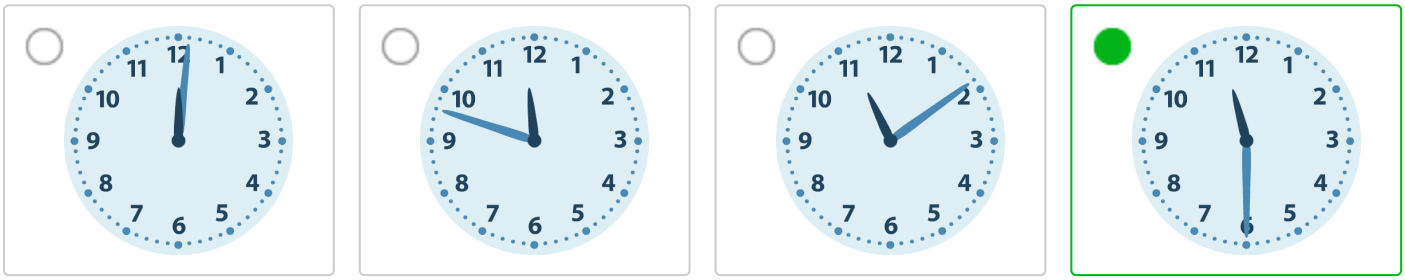

Welche Uhr zeigt 11:30?