Welche Uhr gehört zur digitalen Uhrzeit (5 und 10 Minuten)?

Die Zeit

Aufgabe 1

1.

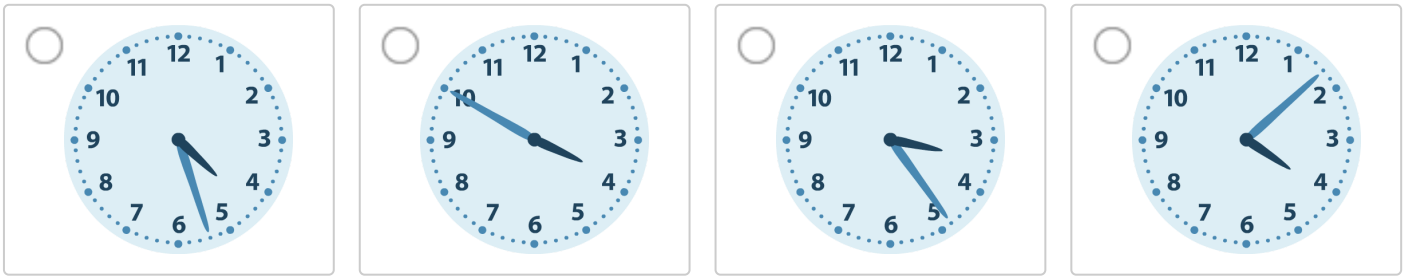

Welche Uhr zeigt 3:50?

2.

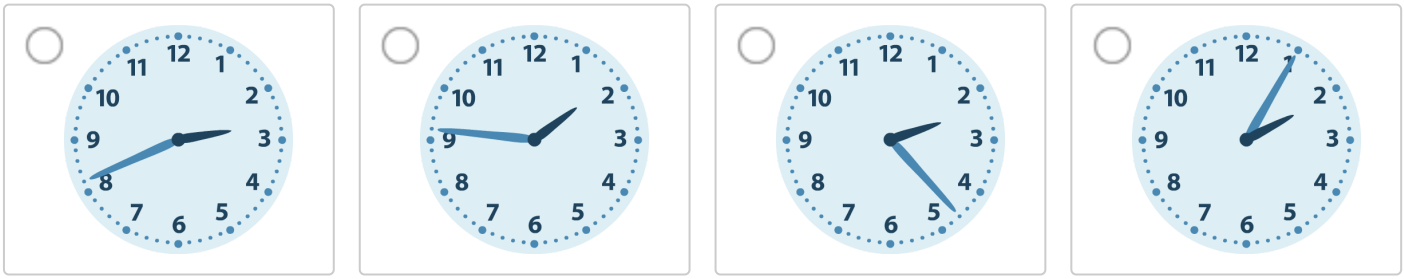

Welche Uhr zeigt 2:05?

3.

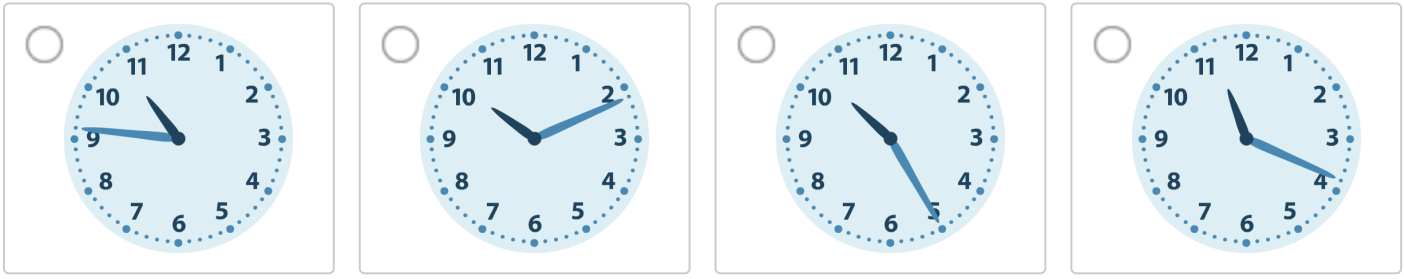

Welche Uhr zeigt 10:25?

4.

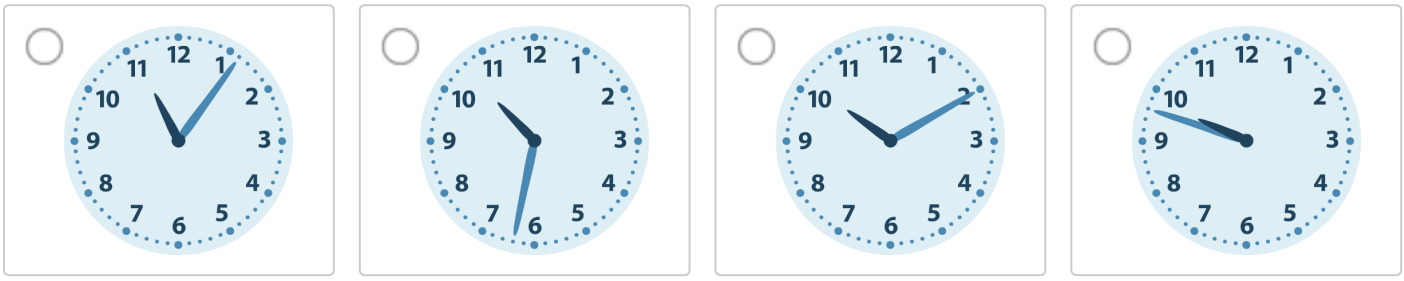

Welche Uhr zeigt 10:10?

Aufgabe 1

1.

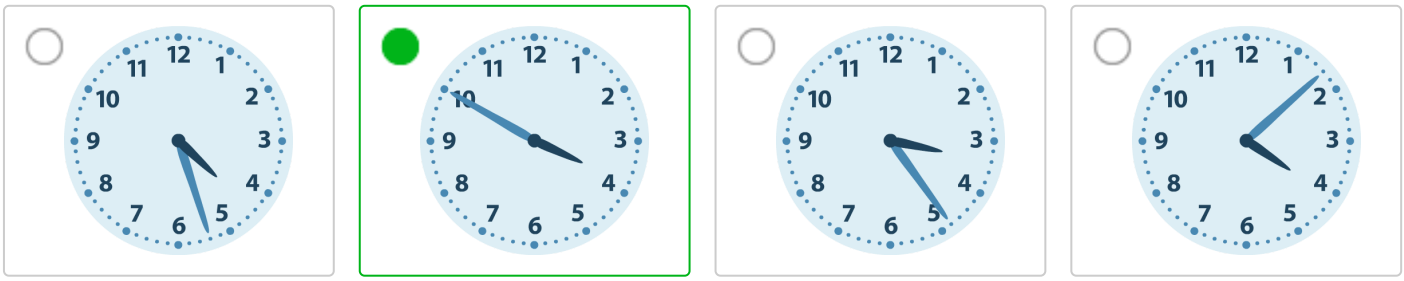

Welche Uhr zeigt 3:50?

2.

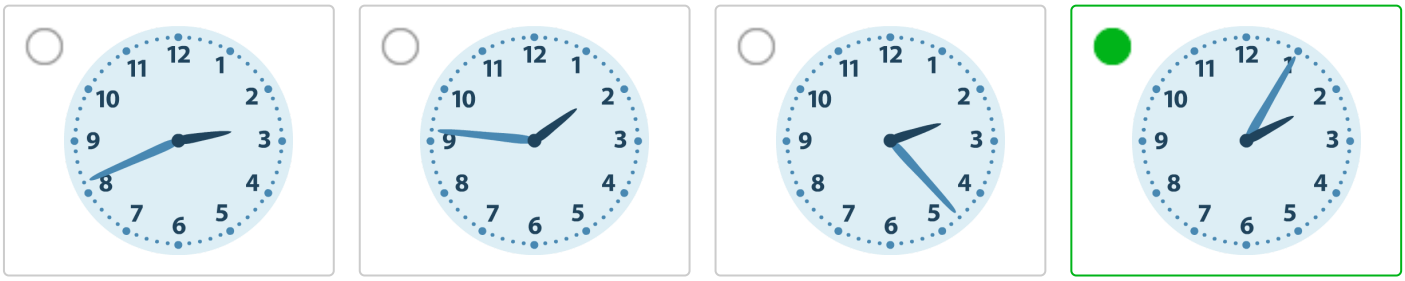

Welche Uhr zeigt 2:05?

3.

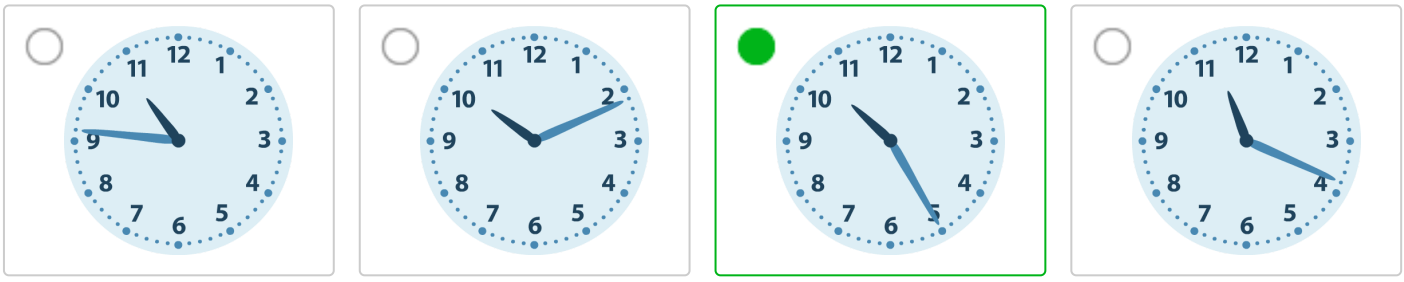

Welche Uhr zeigt 10:25?

4.

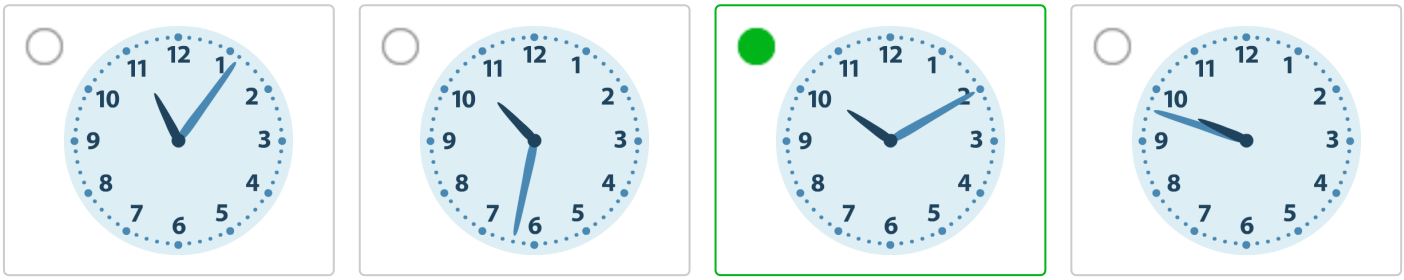

Welche Uhr zeigt 10:10?