Welche Uhr passt zur digitalen Zeitangabe? (ganze Stunden)

Die Zeit

Aufgabe 1

1.

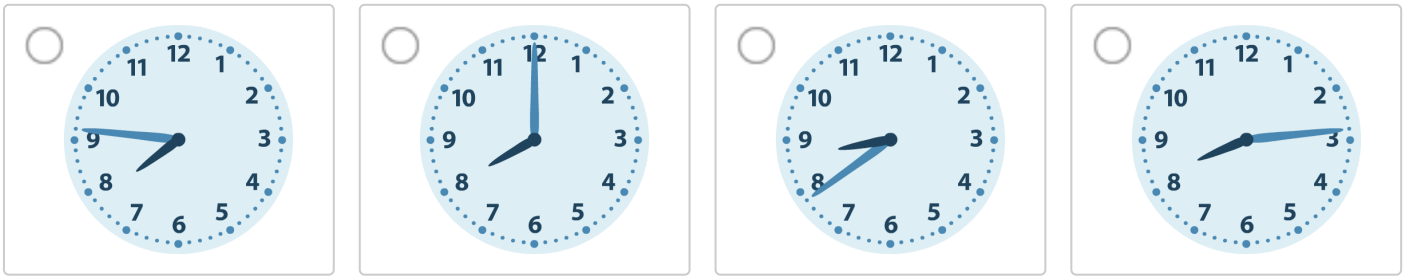

Welche Uhr zeigt 8:00?

2.

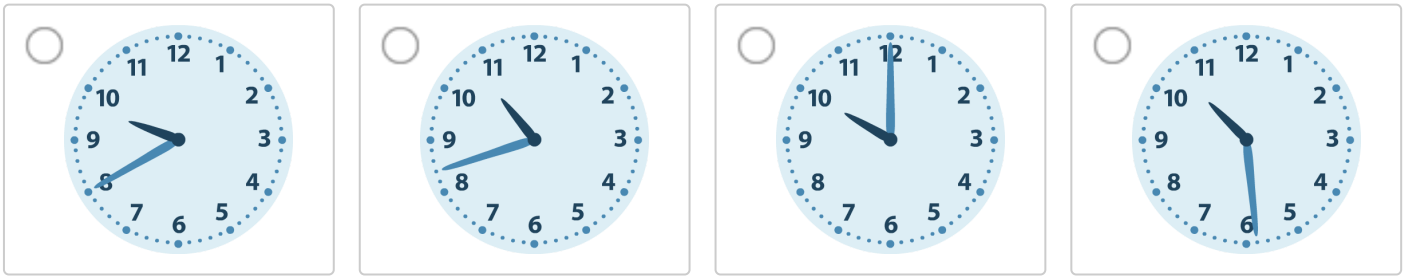

Welche Uhr zeigt 10:00?

3.

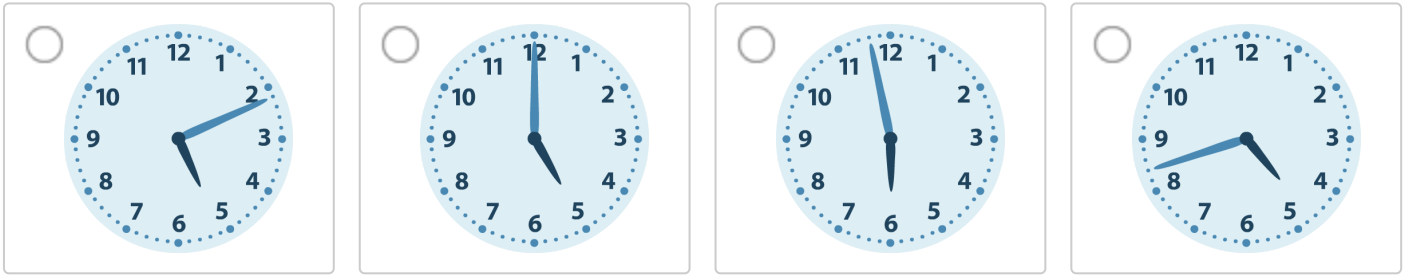

Welche Uhr zeigt 5:00?

4.

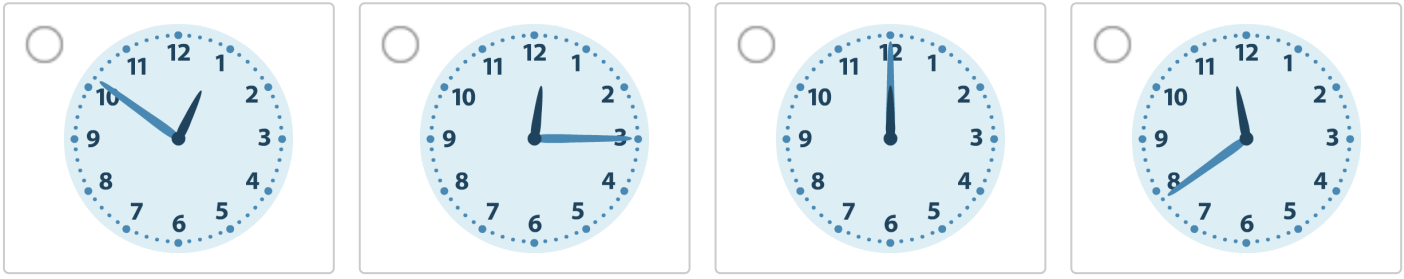

Welche Uhr zeigt 12:00?

Aufgabe 1

1.

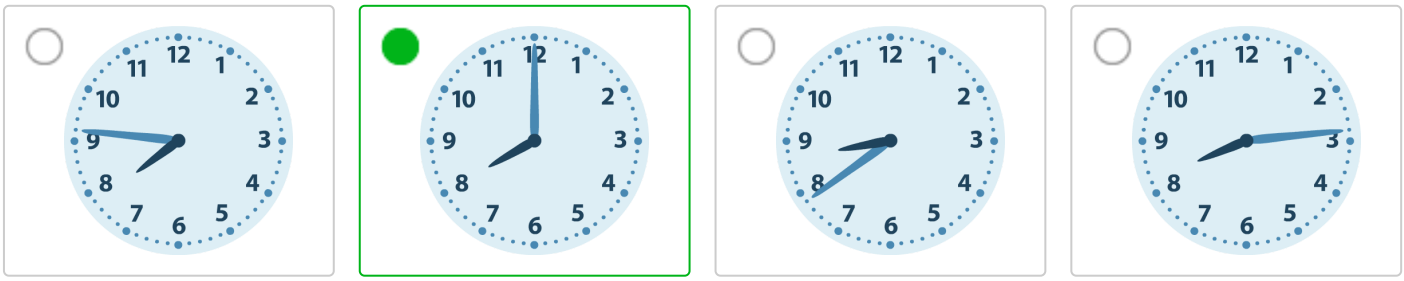

Welche Uhr zeigt 8:00?

2.

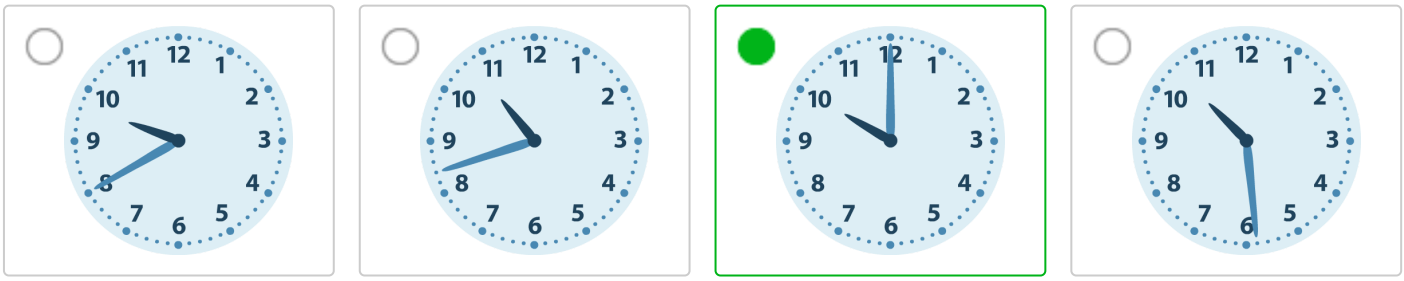

Welche Uhr zeigt 10:00?

3.

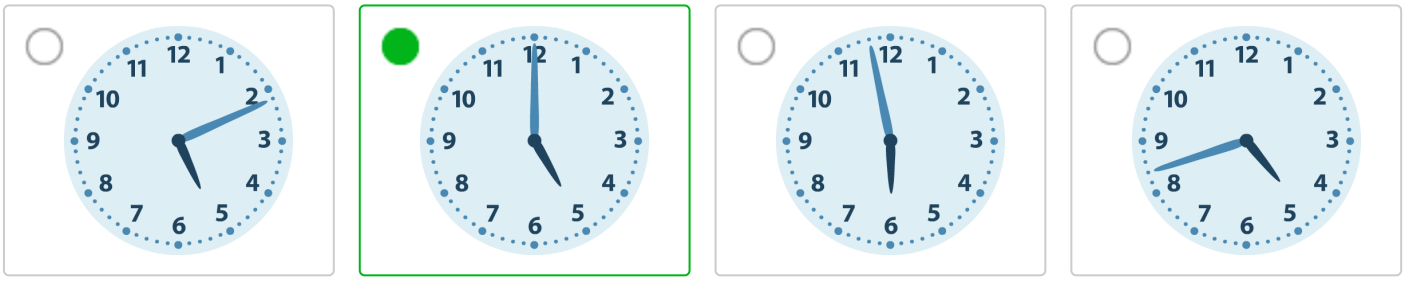

Welche Uhr zeigt 5:00?

4.

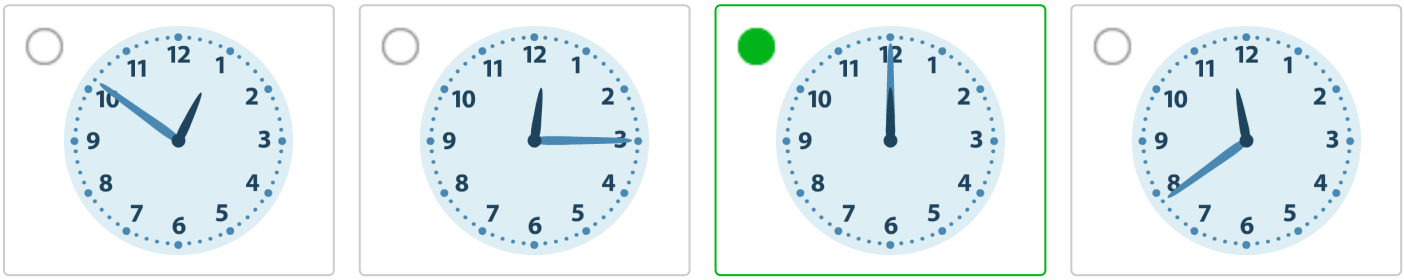

Welche Uhr zeigt 12:00?