Welche Uhr passt zur digitalen Zeitangabe (gemischt)?

Die Zeit

Aufgabe 1

1.

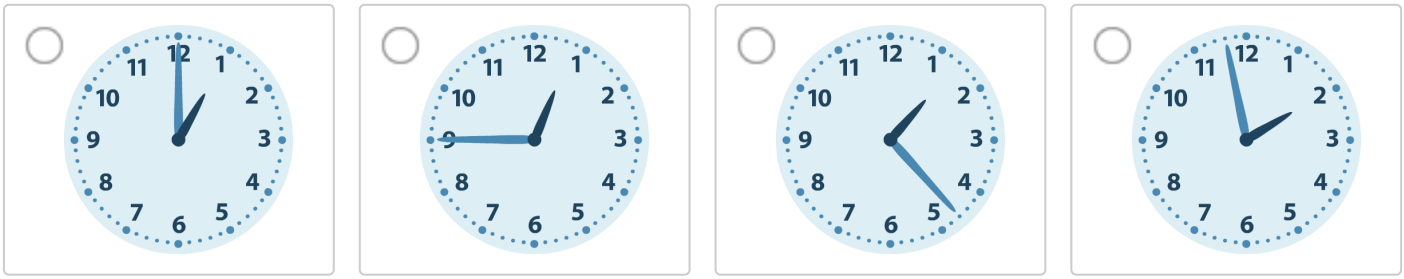

Welche Uhr zeigt 1:00?

2.

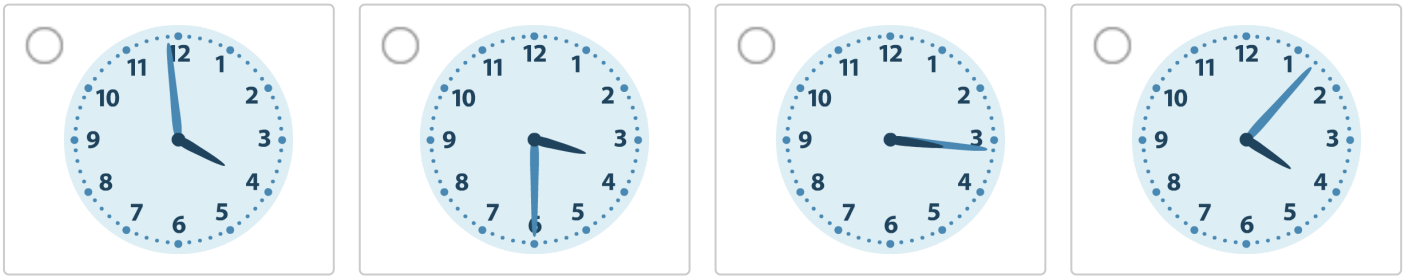

Welche Uhr zeigt 3:30?

3.

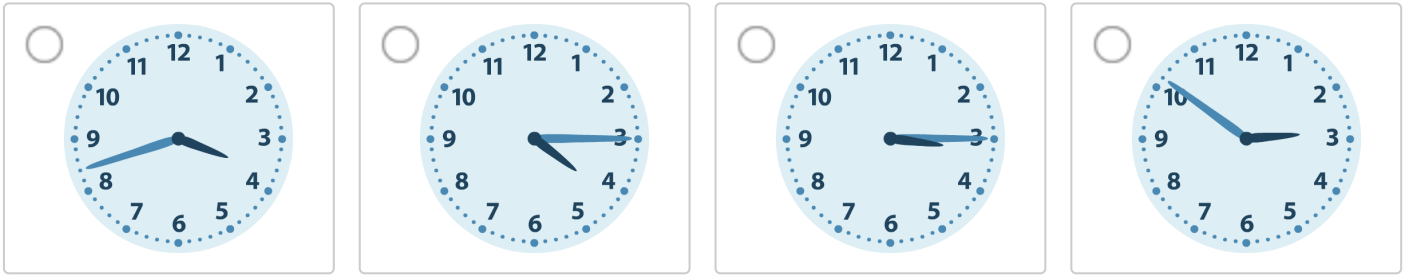

Welche Uhr zeigt 3:15?

4.

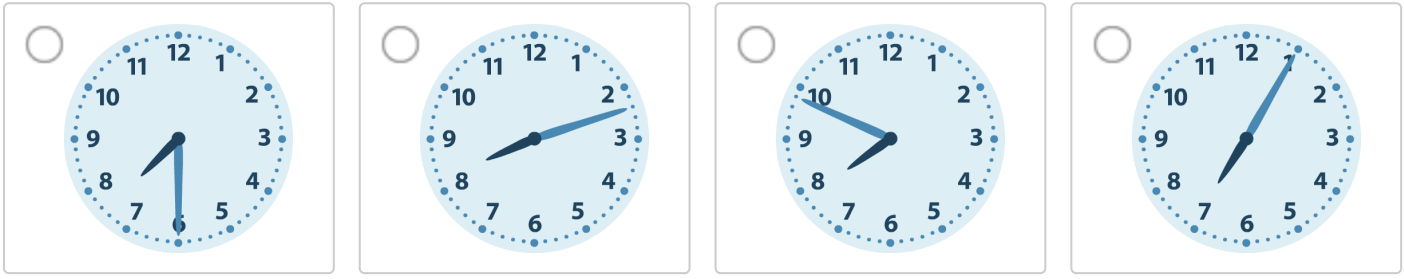

Welche Uhr zeigt 7:30?

Aufgabe 1

1.

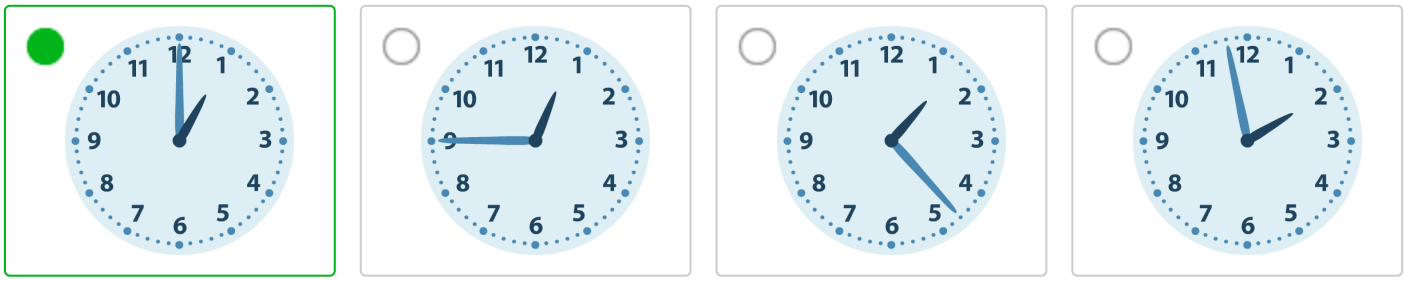

Welche Uhr zeigt 1:00?

2.

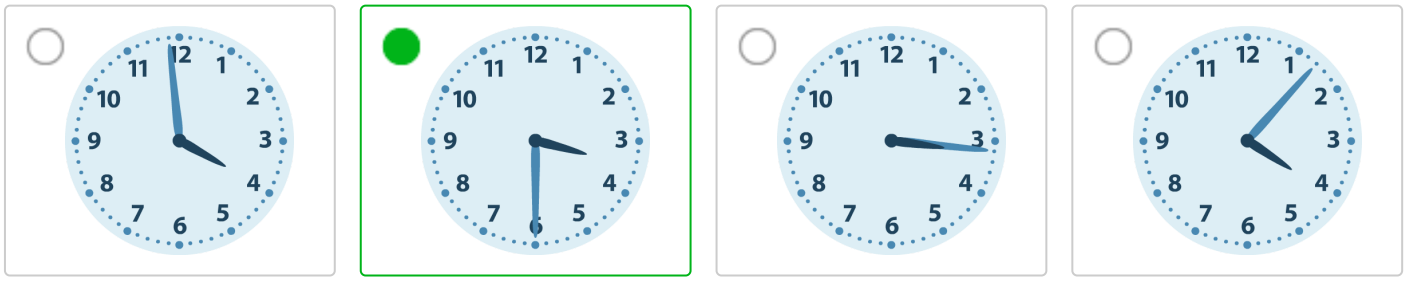

Welche Uhr zeigt 3:30?

3.

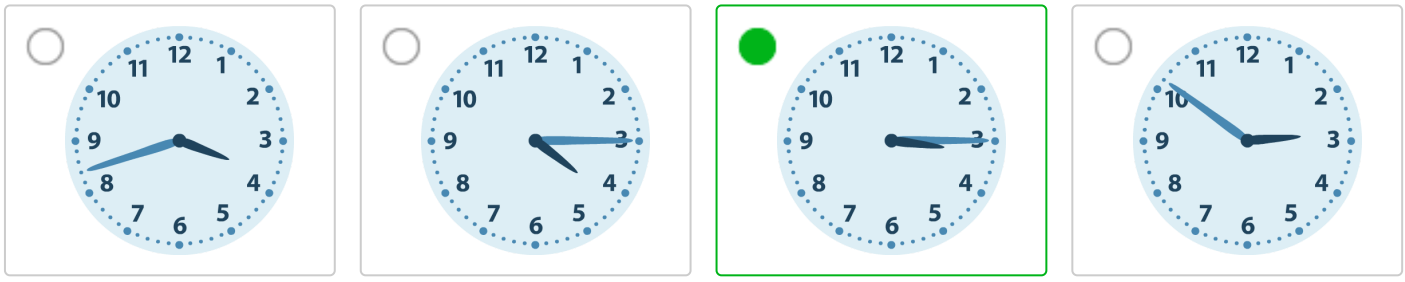

Welche Uhr zeigt 3:15?

4.

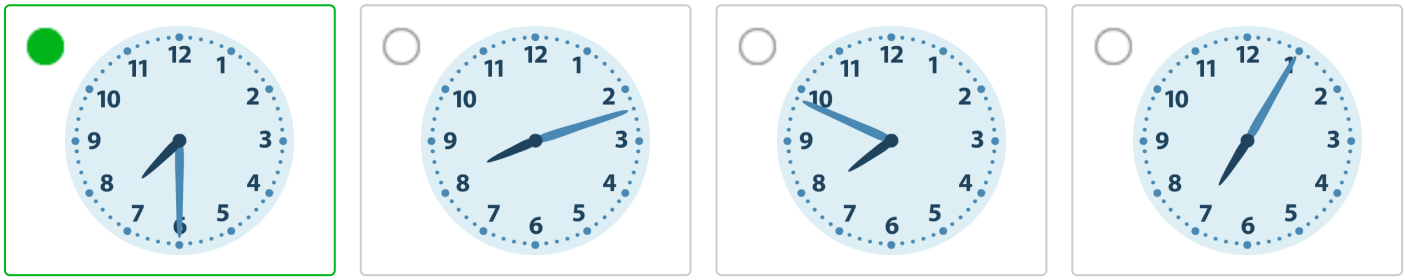

Welche Uhr zeigt 7:30?