Welche Uhr passt zur digitalen Zeitangabe (ganze und halbe Stunden)?

Die Zeit

Aufgabe 1

1.

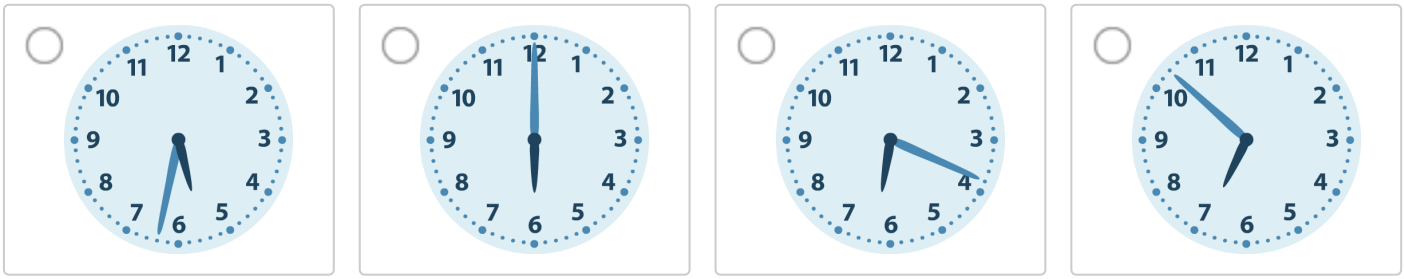

Welche Uhr zeigt 6:00?

2.

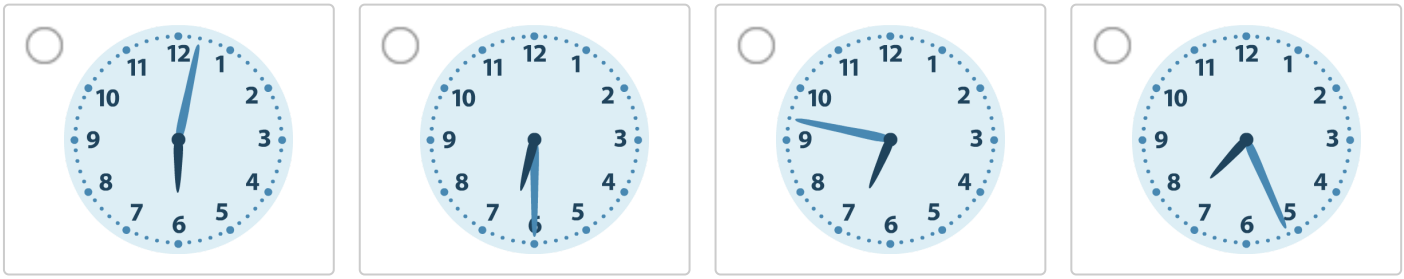

Welche Uhr zeigt 6:30?

3.

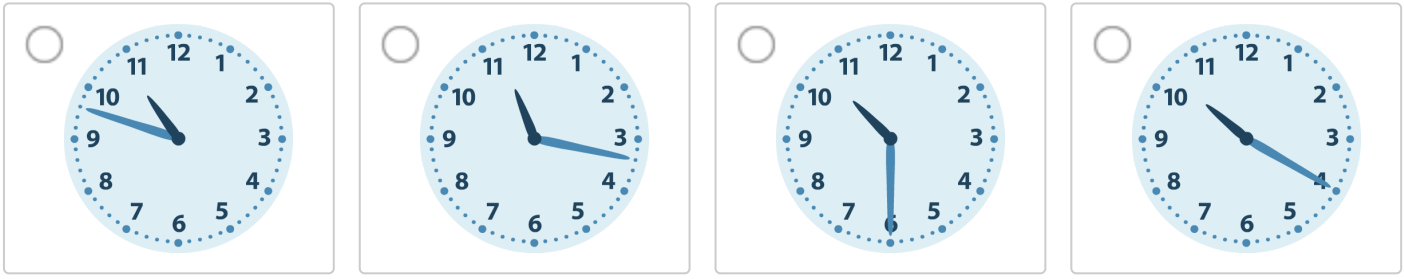

Welche Uhr zeigt 10:30?

4.

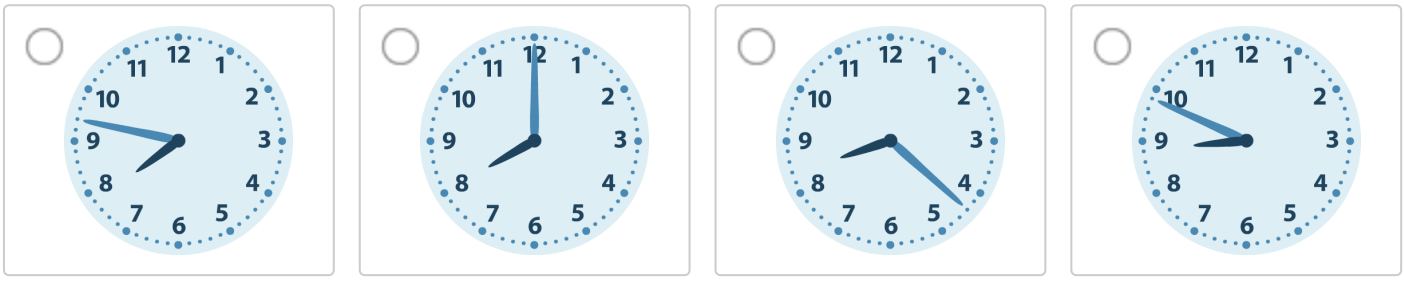

Welche Uhr zeigt 8:00?

Aufgabe 1

1.

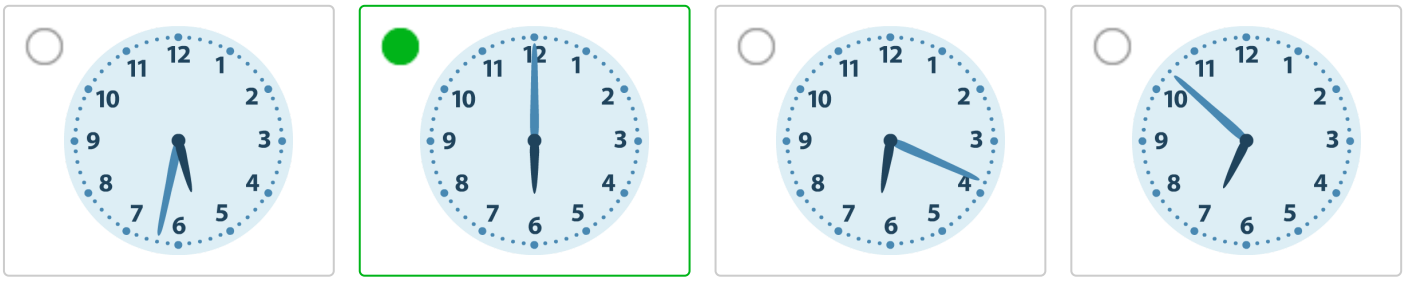

Welche Uhr zeigt 6:00?

2.

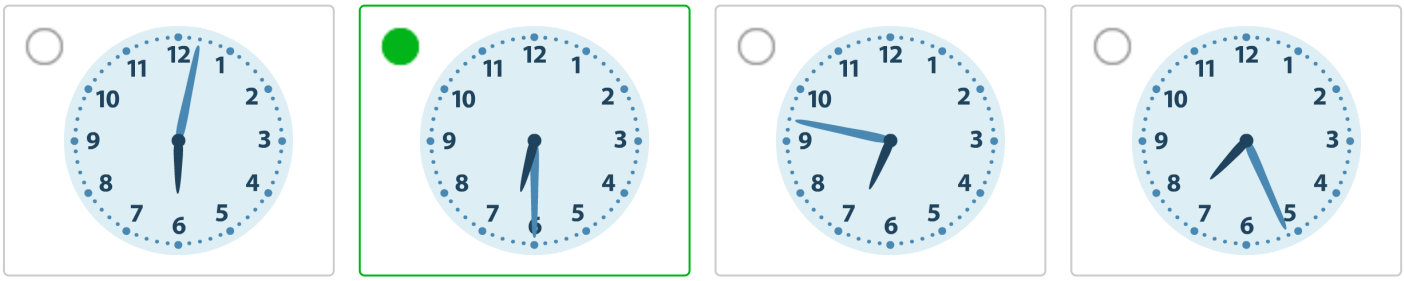

Welche Uhr zeigt 6:30?

3.

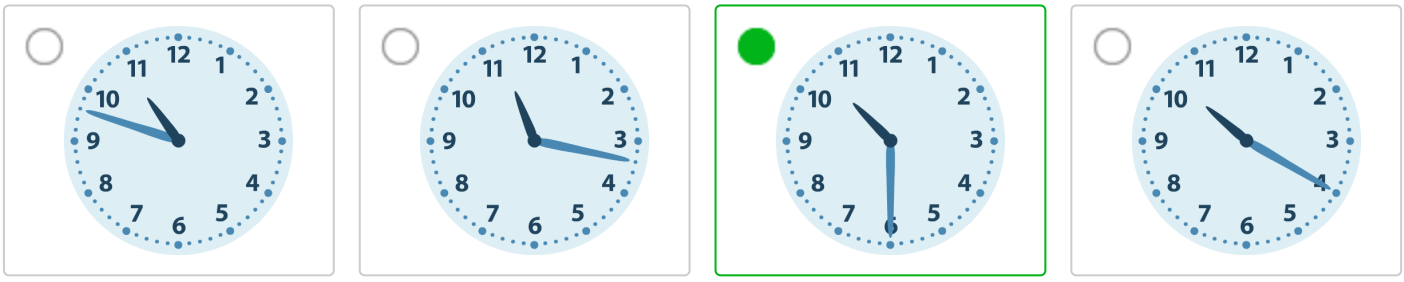

Welche Uhr zeigt 10:30?

4.

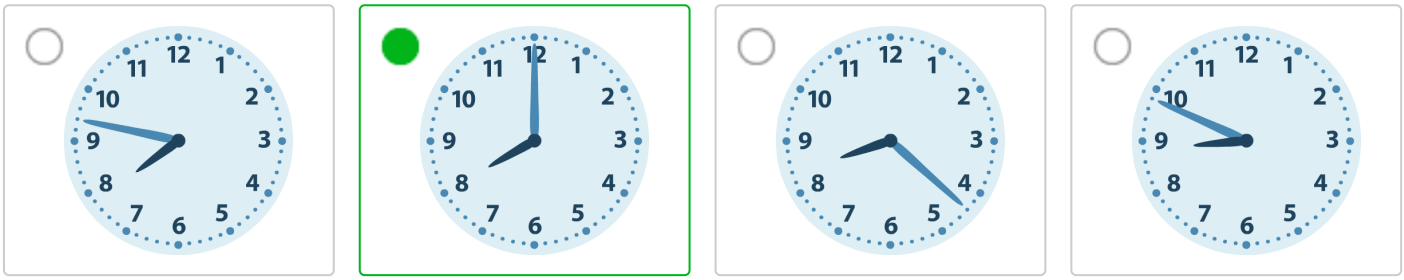

Welche Uhr zeigt 8:00?