Welche Uhr passt zur digitalen Zeitangabe (gemischt)?

Die Zeit

Aufgabe 1

1.

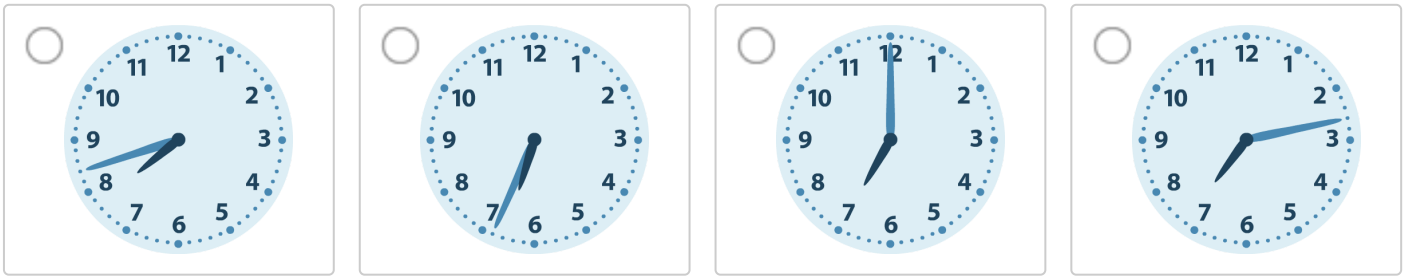

Welche Uhr zeigt 7:00?

2.

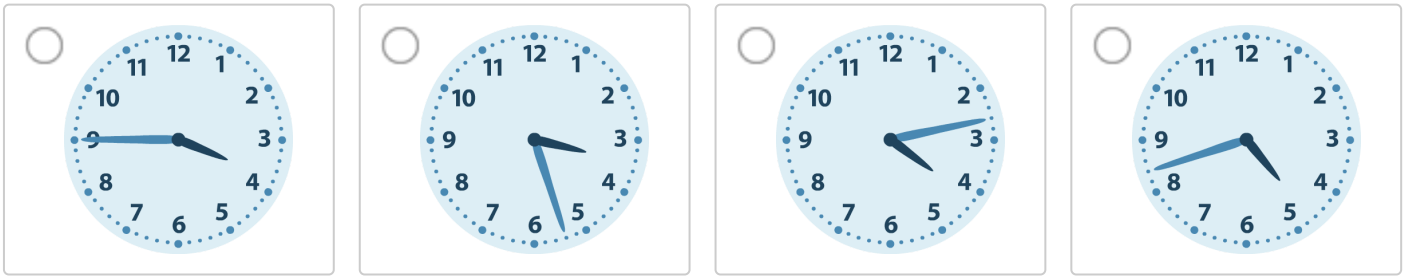

Welche Uhr zeigt 3:45?

3.

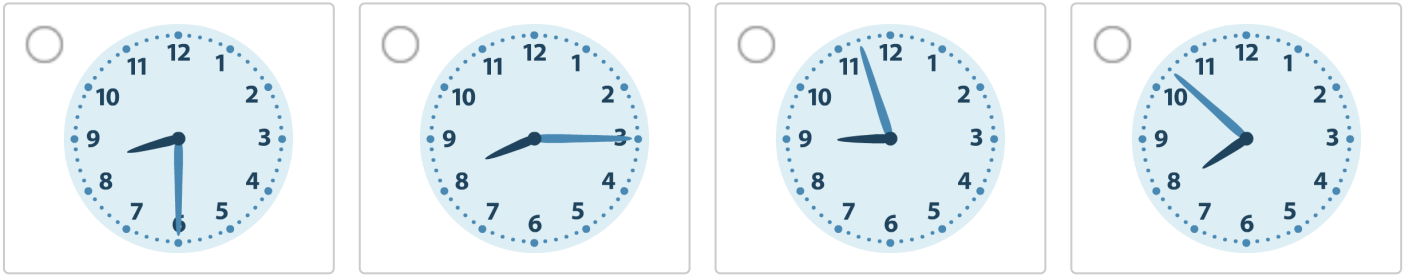

Welche Uhr zeigt 8:15?

4.

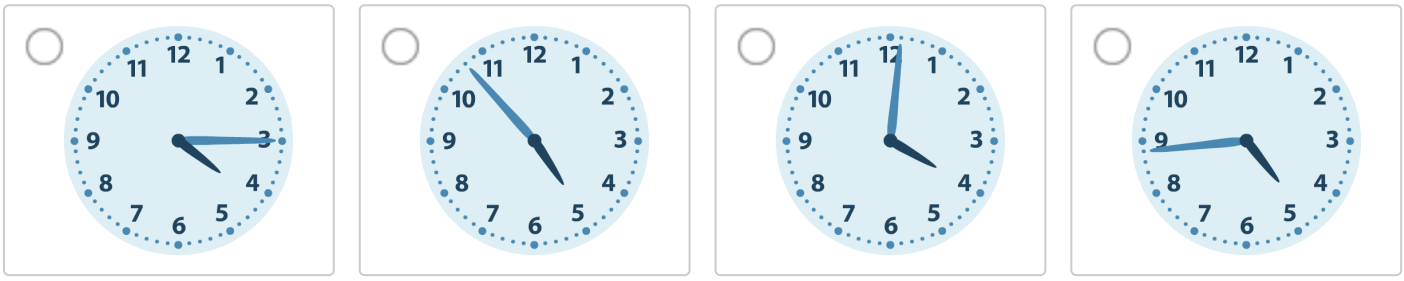

Welche Uhr zeigt 4:15?

Aufgabe 1

1.

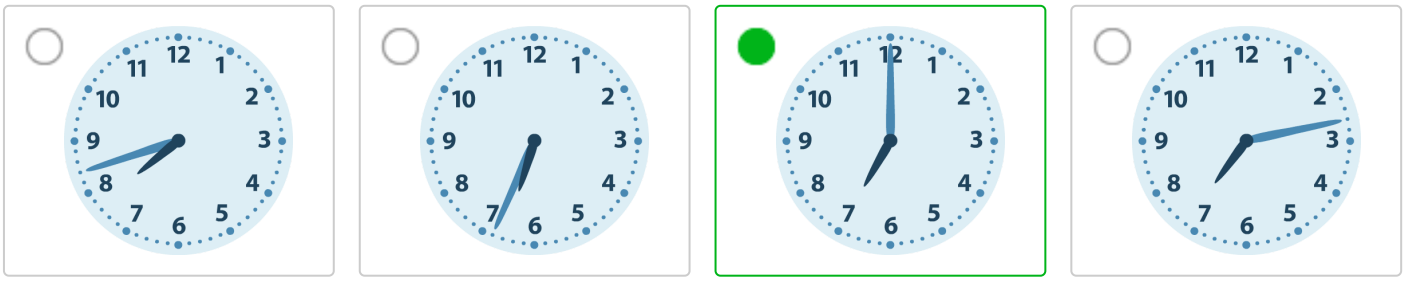

Welche Uhr zeigt 7:00?

2.

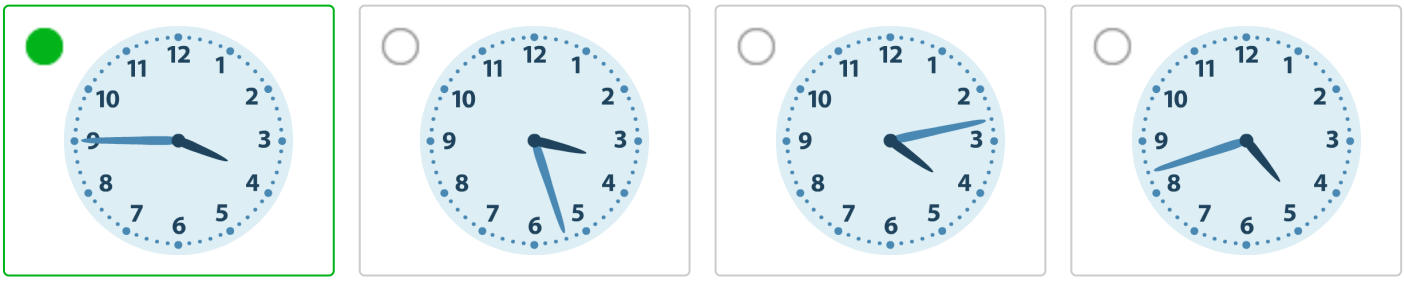

Welche Uhr zeigt 3:45?

3.

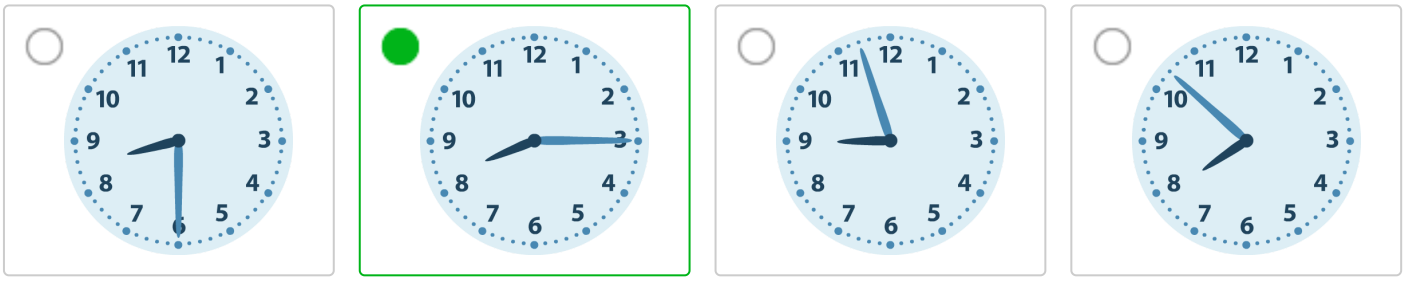

Welche Uhr zeigt 8:15?

4.

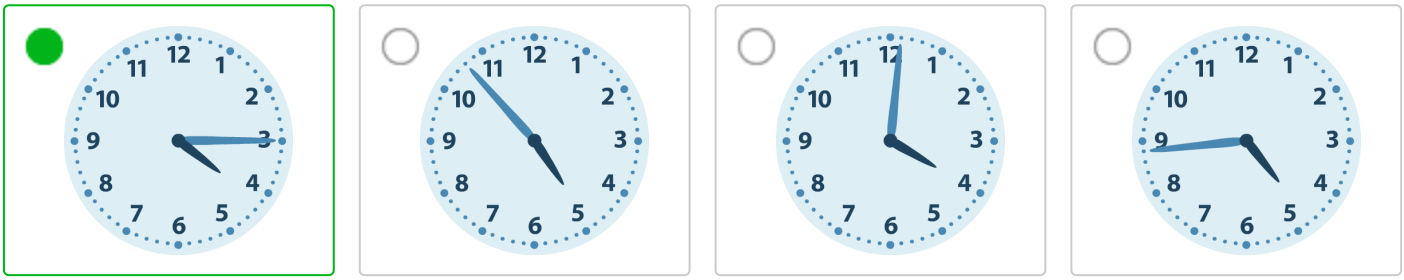

Welche Uhr zeigt 4:15?