Welche Uhr passt zur digitalen Zeitangabe? (Ganze, halbe und viertel Stunden)

Die Zeit

Aufgabe 1

1.

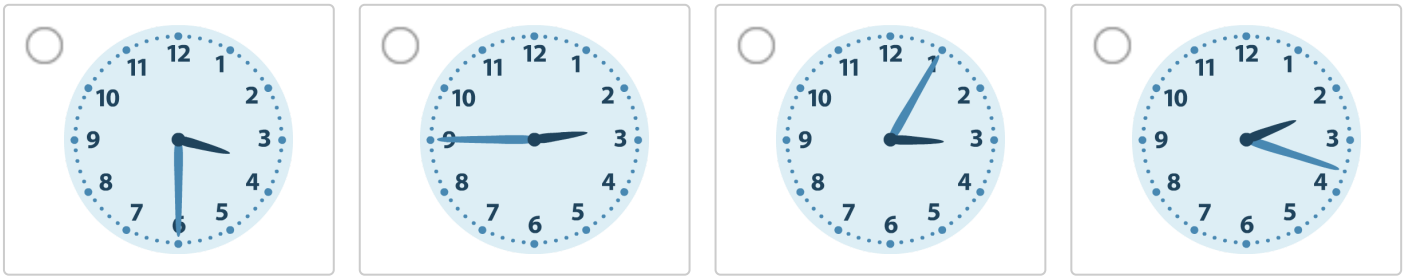

Welche Uhr zeigt 2:45?

2.

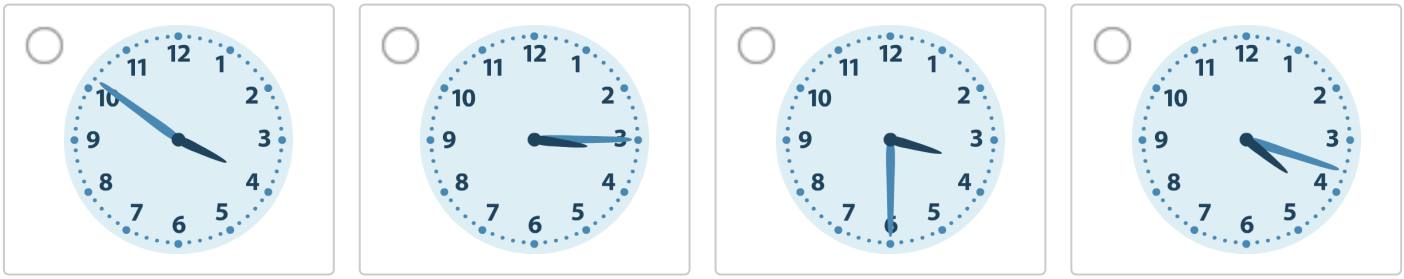

Welche Uhr zeigt 3:30?

3.

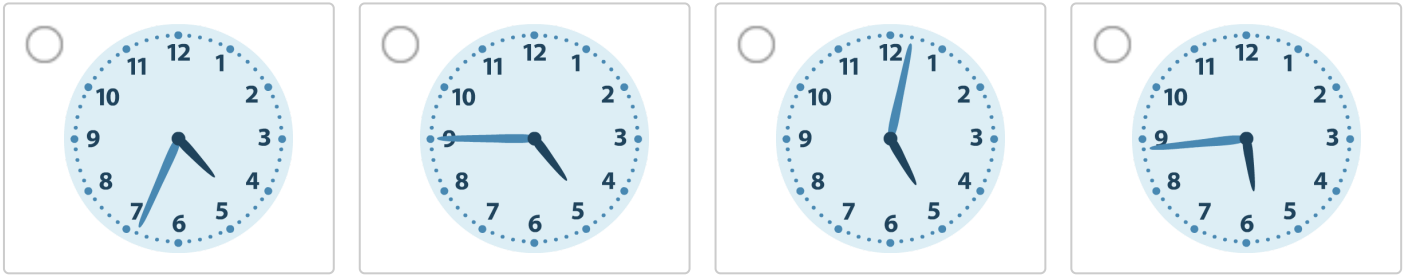

Welche Uhr zeigt 4:45?

4.

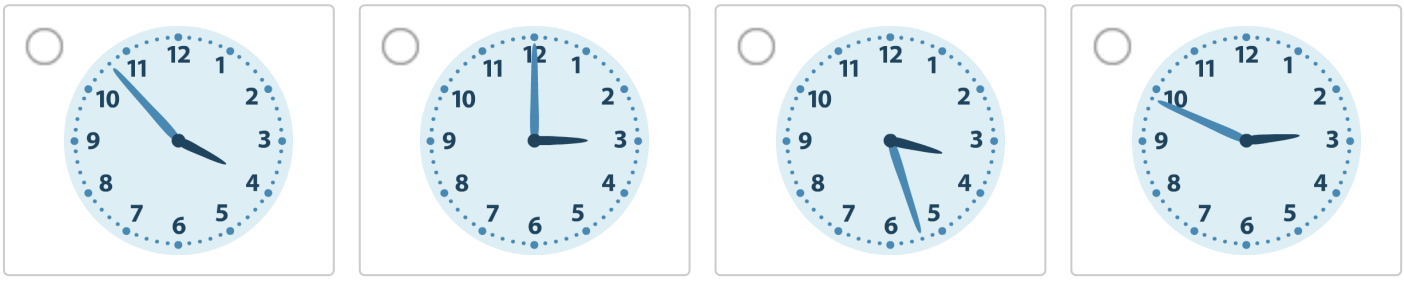

Welche Uhr zeigt 3:00?

Aufgabe 1

1.

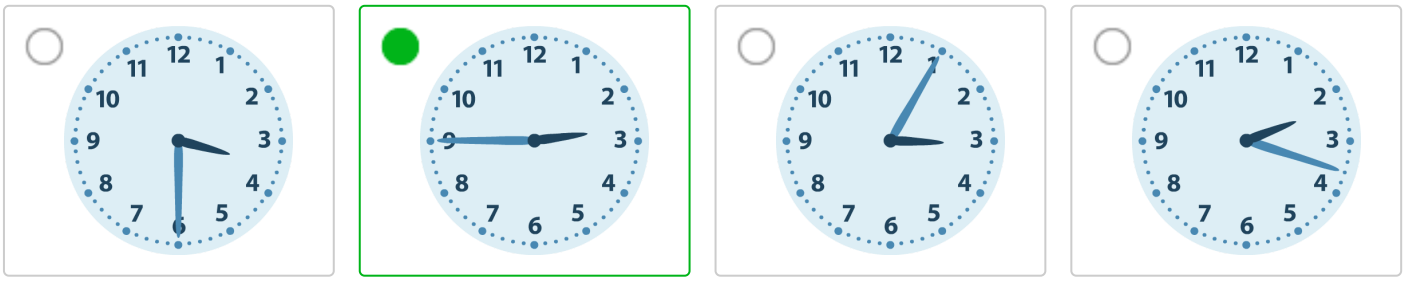

Welche Uhr zeigt 2:45?

2.

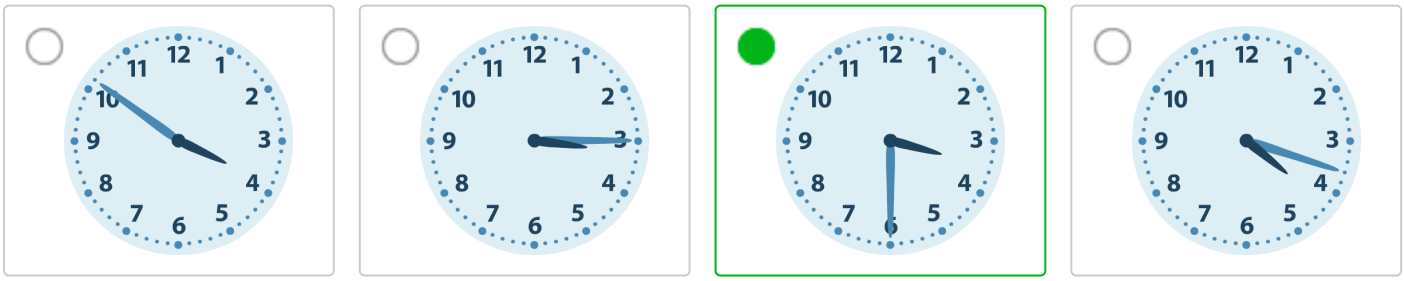

Welche Uhr zeigt 3:30?

3.

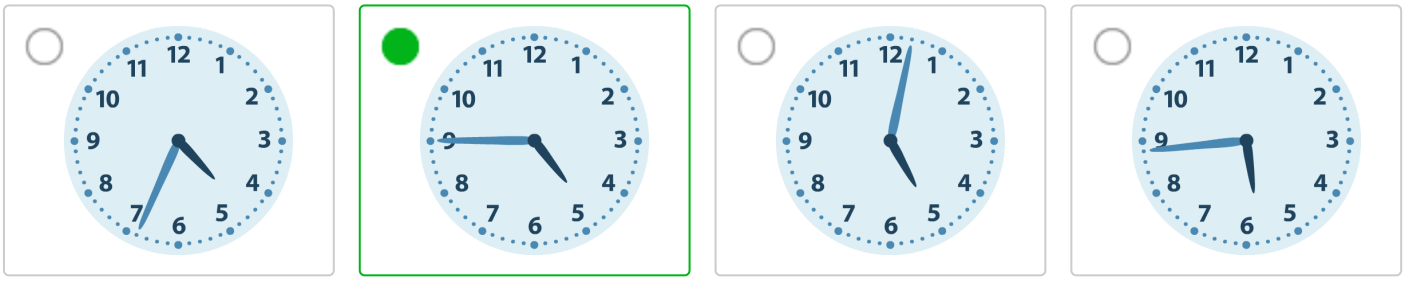

Welche Uhr zeigt 4:45?

4.

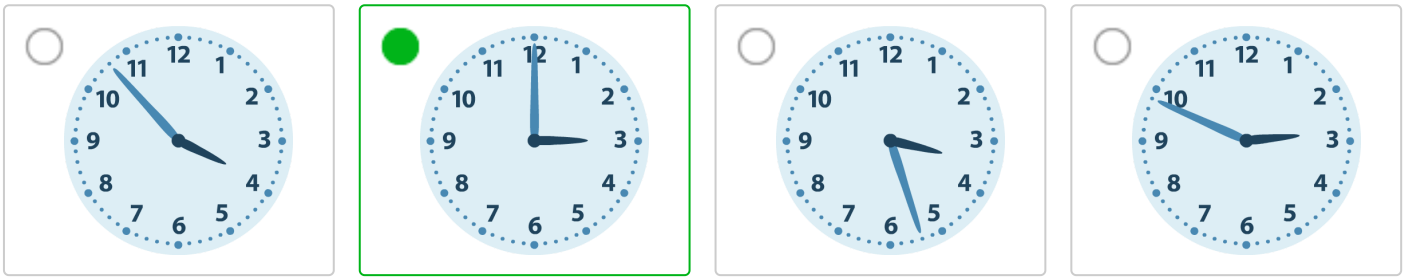

Welche Uhr zeigt 3:00?