Eierkartons

Name: .....

1 Fülle die Eierkartons. Wie viele Eier fehlen?

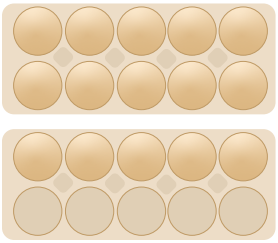
5

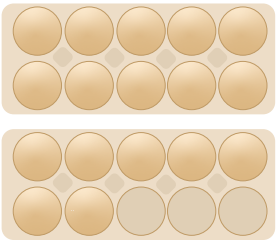

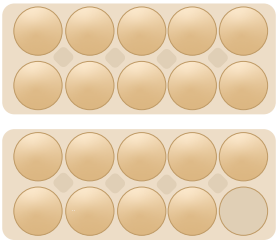

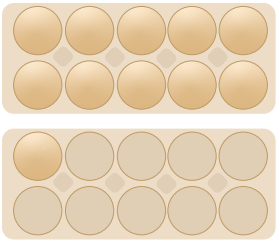

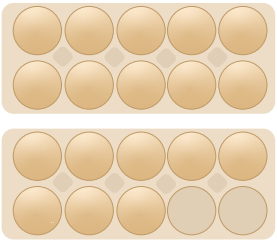

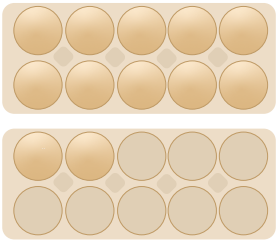

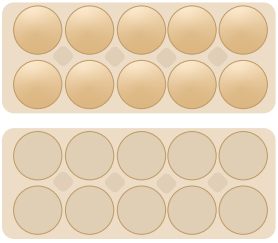

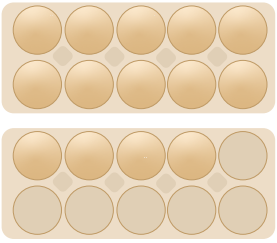

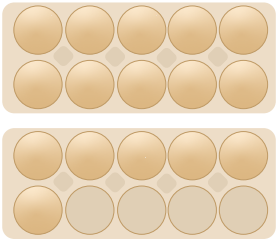

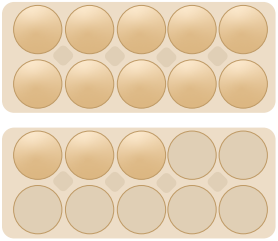

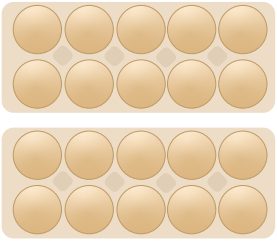

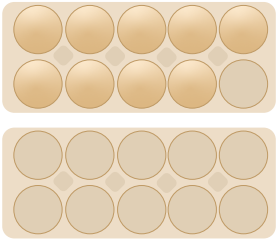

2 Male die Rechnung mit zwei Farben. Rechne aus.

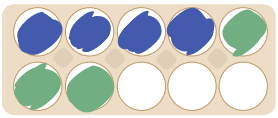
4 + 3 = ...

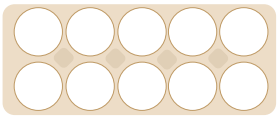
2 + 8 = ...

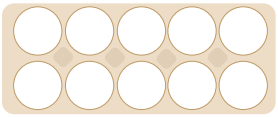
3 + 6 = ...

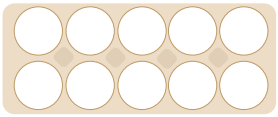
6 + 2 = ...