Welche Uhr gehört zur digitalen Uhrzeit (5 und 10 Minuten)?

Uhrzeit

Aufgabe 1

1.

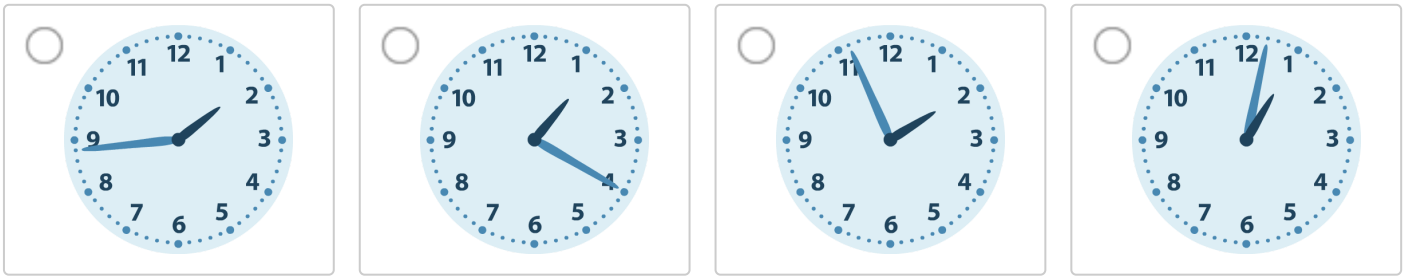

Welche Uhr zeigt 1:20?

2.

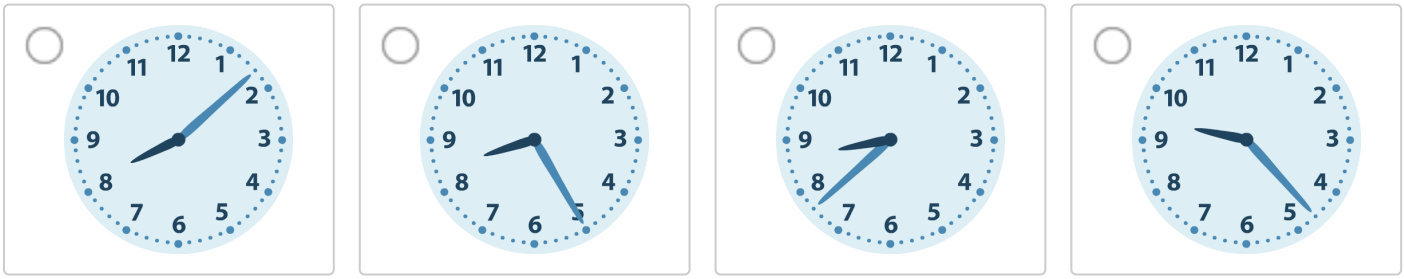

Welche Uhr zeigt 8:25?

3.

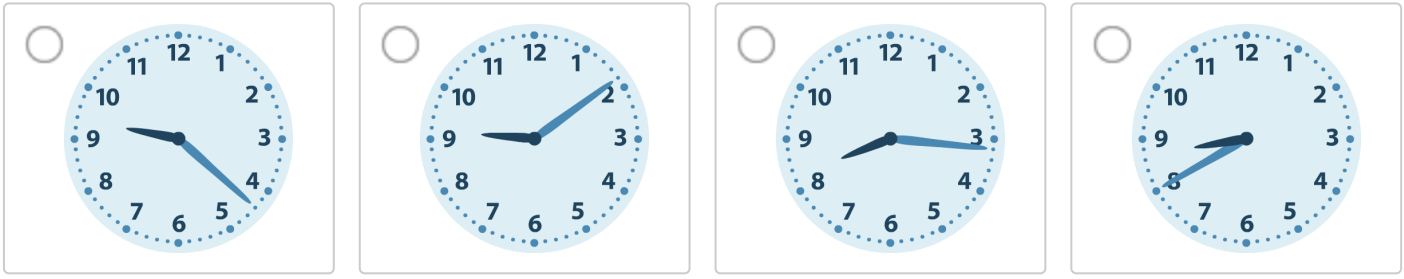

Welche Uhr zeigt 8:40?

4.

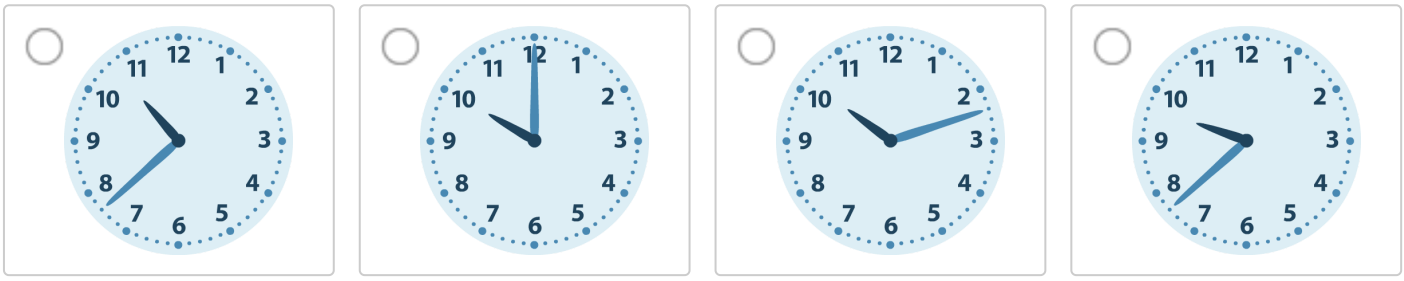

Welche Uhr zeigt 10:00?

Welche Uhr gehört zur digitalen Uhrzeit (5 und 10 Minuten)? | ANTWORTEN

Uhrzeit

Aufgabe 1

1.

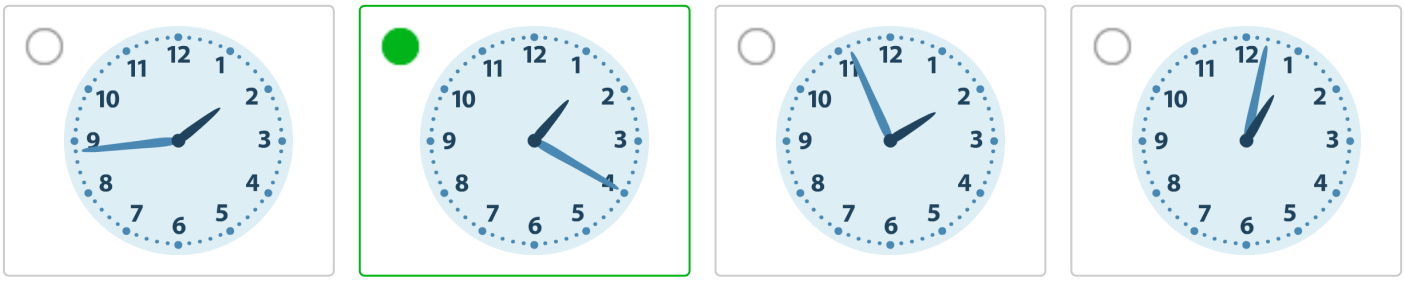

Welche Uhr zeigt 1:20?

2.

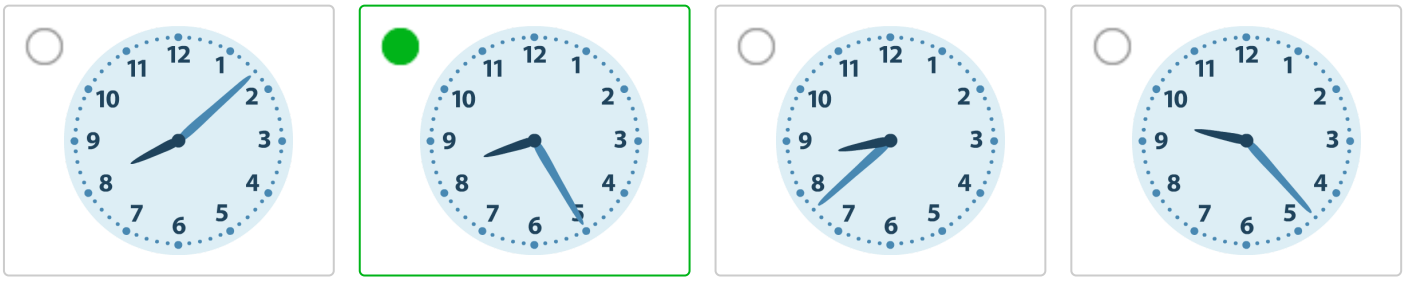

Welche Uhr zeigt 8:25?

3.

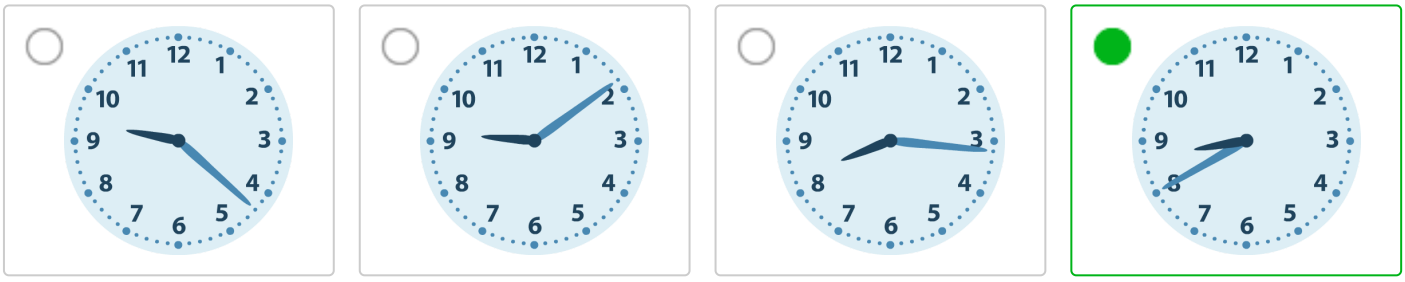

Welche Uhr zeigt 8:40?

4.

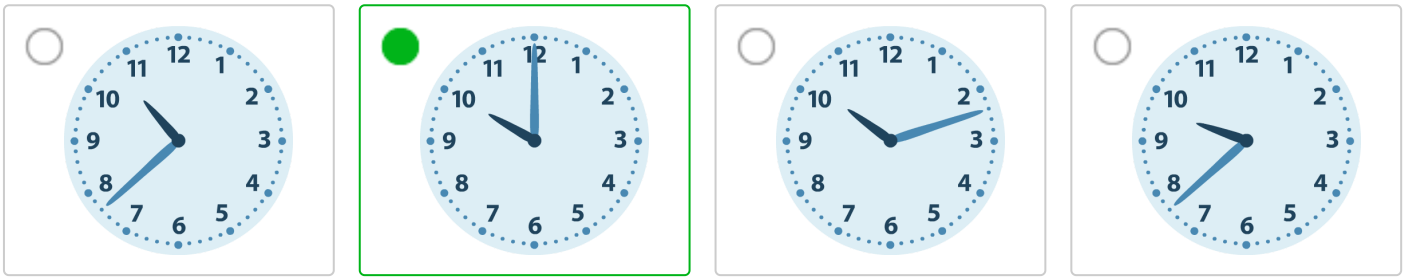

Welche Uhr zeigt 10:00?