Welche Uhr gehört zur digitalen Uhrzeit (Minuten)?

Uhrzeit

Aufgabe 1

1.

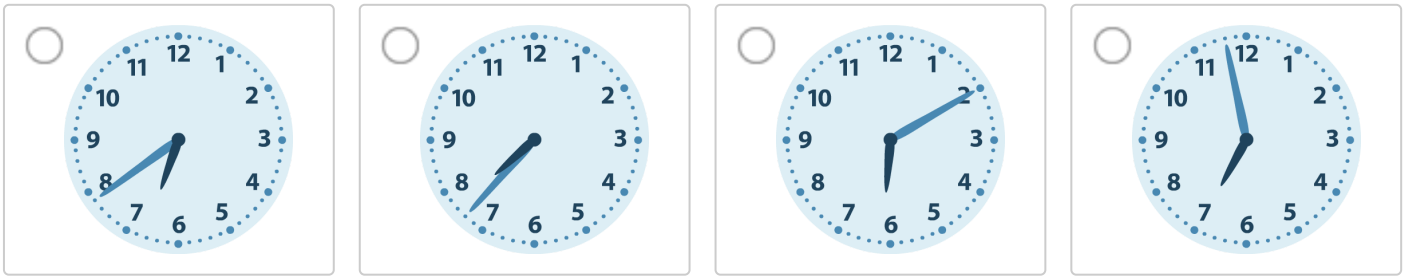

Welche Uhr zeigt 6:39?

2.

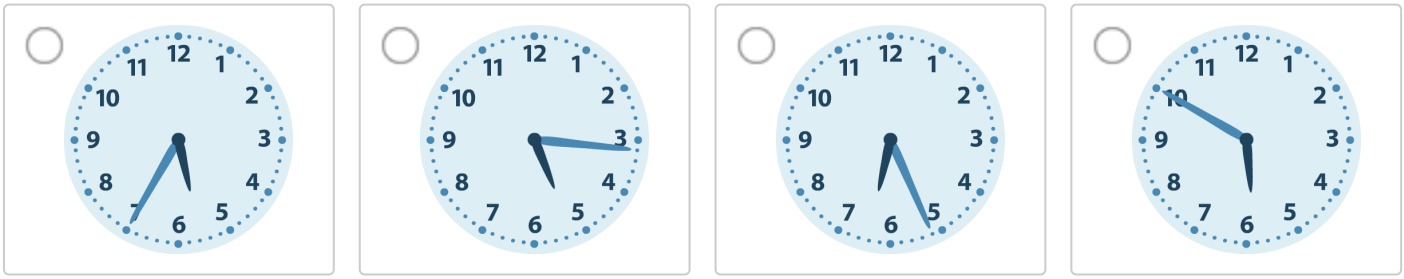

Welche Uhr zeigt 5:35?

3.

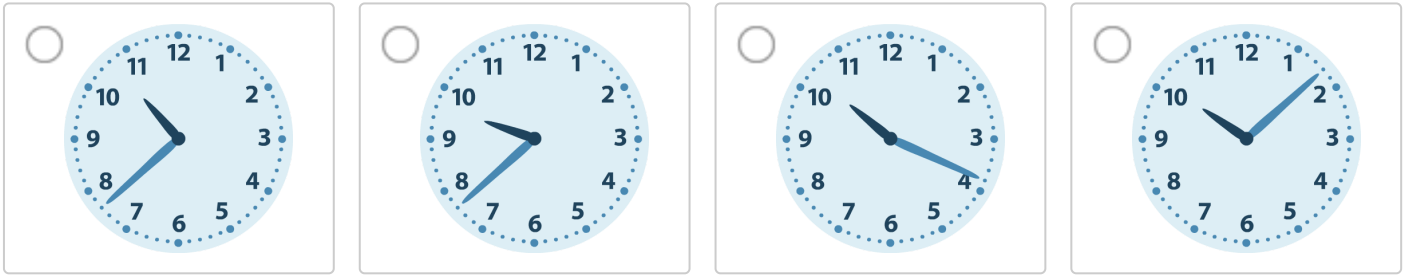

Welche Uhr zeigt 10:08?

4.

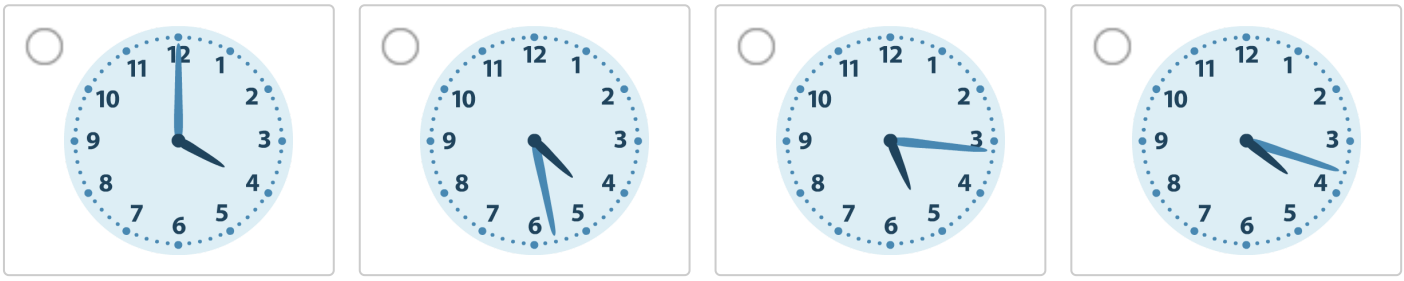

Welche Uhr zeigt 4:18?

Aufgabe 1

1.

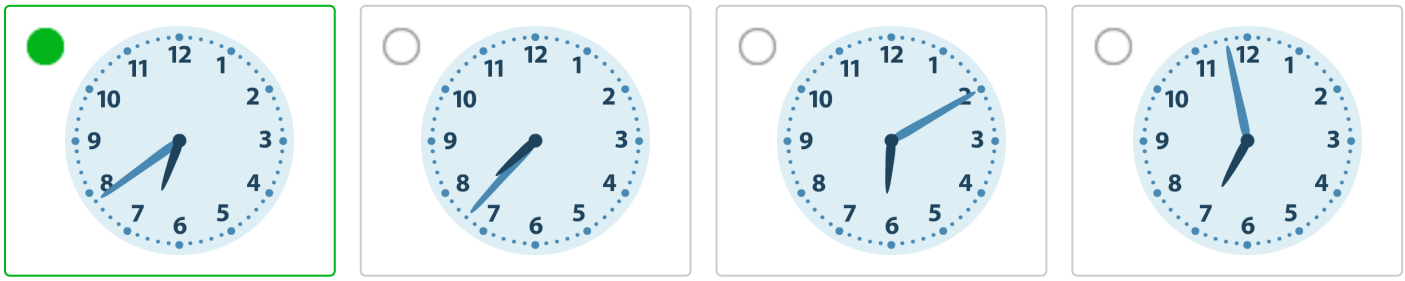

Welche Uhr zeigt 6:39?

2.

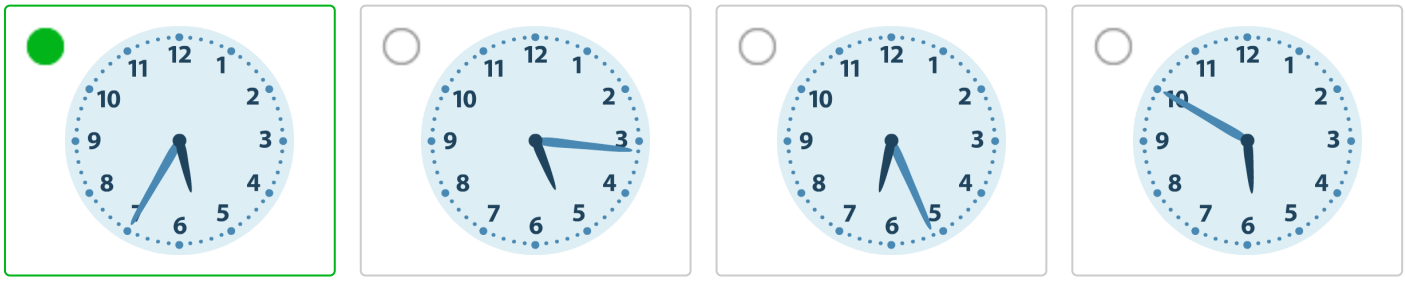

Welche Uhr zeigt 5:35?

3.

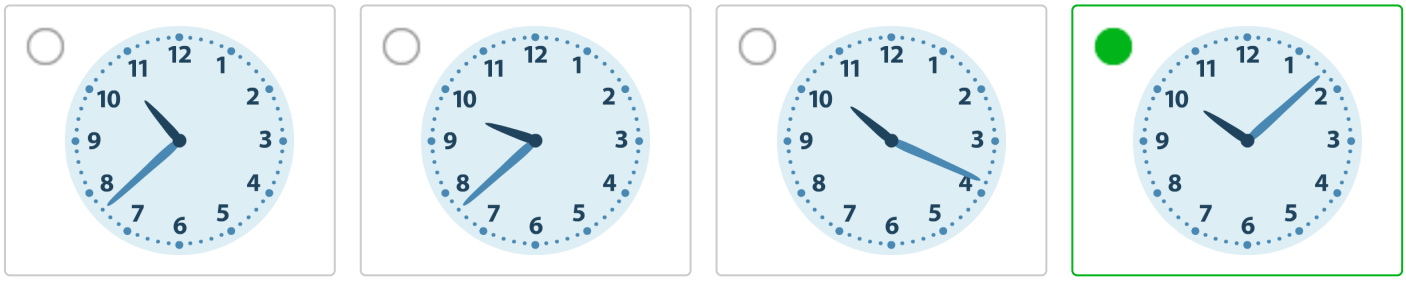

Welche Uhr zeigt 10:08?

4.

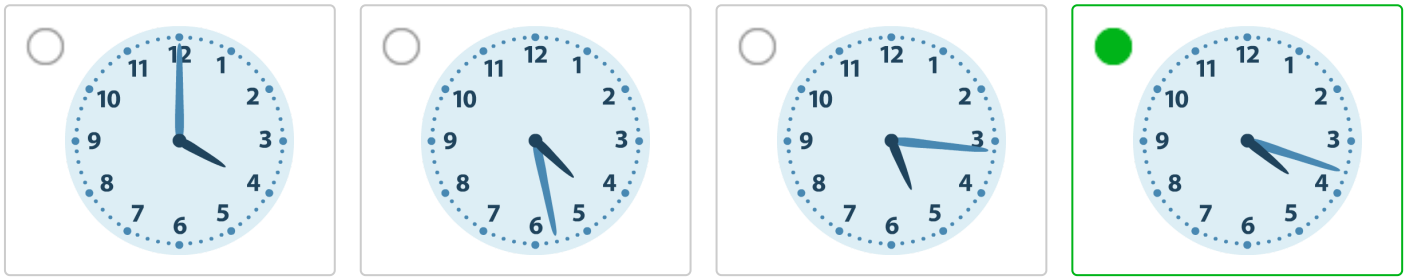

Welche Uhr zeigt 4:18?