Welche Uhr gehört zur digitalen Uhrzeit (Minuten)?

Uhrzeit

Aufgabe 1

1.

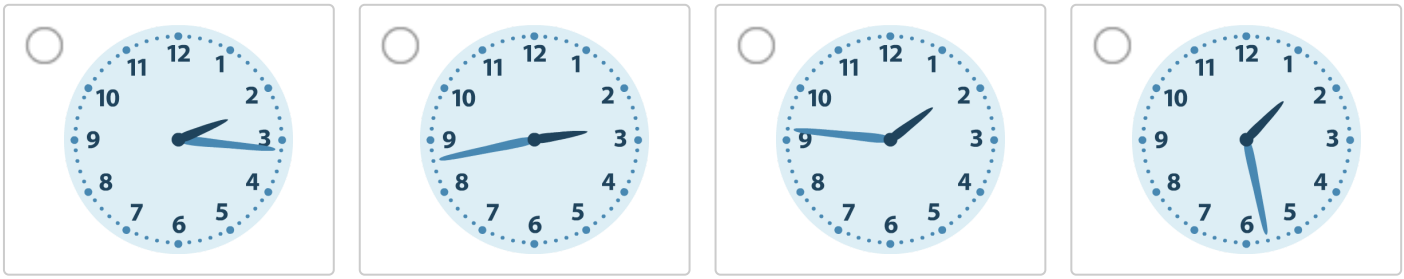

Welche Uhr zeigt 1:46?

2.

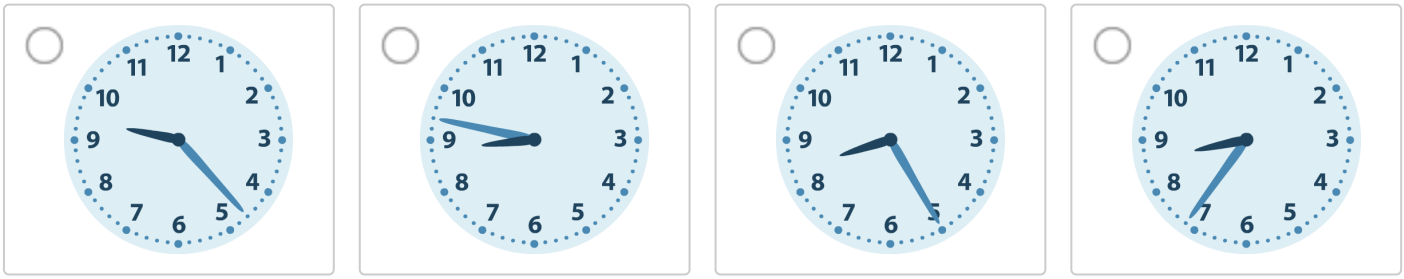

Welche Uhr zeigt 8:36?

3.

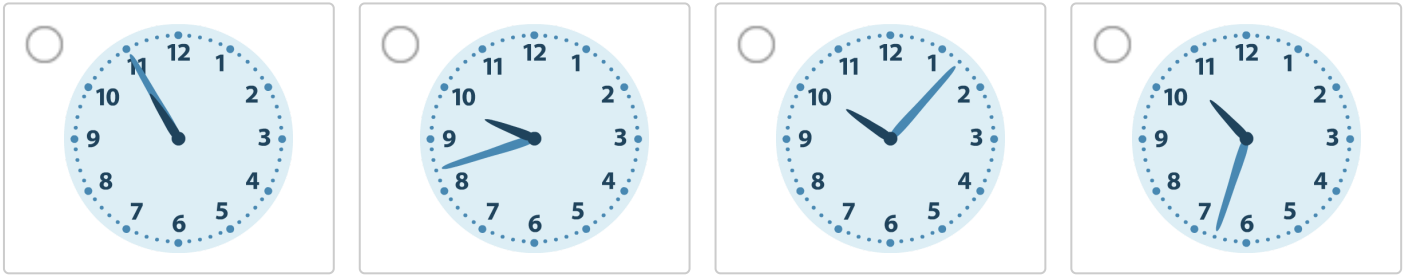

Welche Uhr zeigt 10:07?

4.

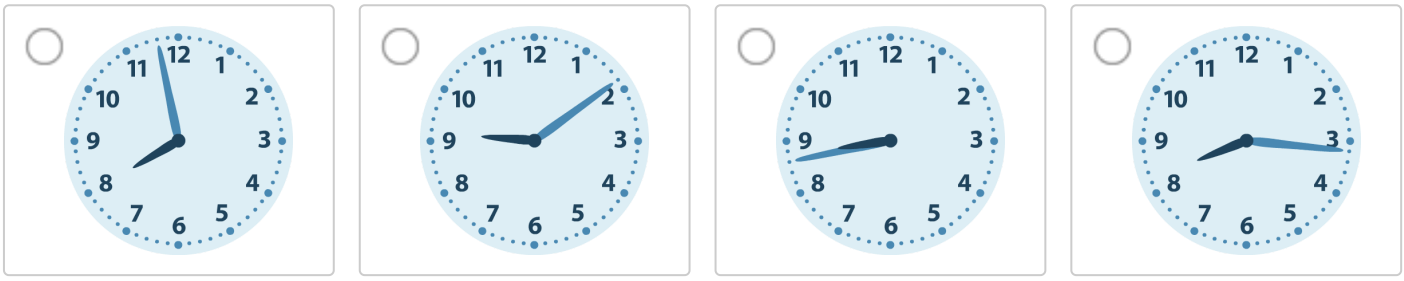

Welche Uhr zeigt 8:16?

Aufgabe 1

1.

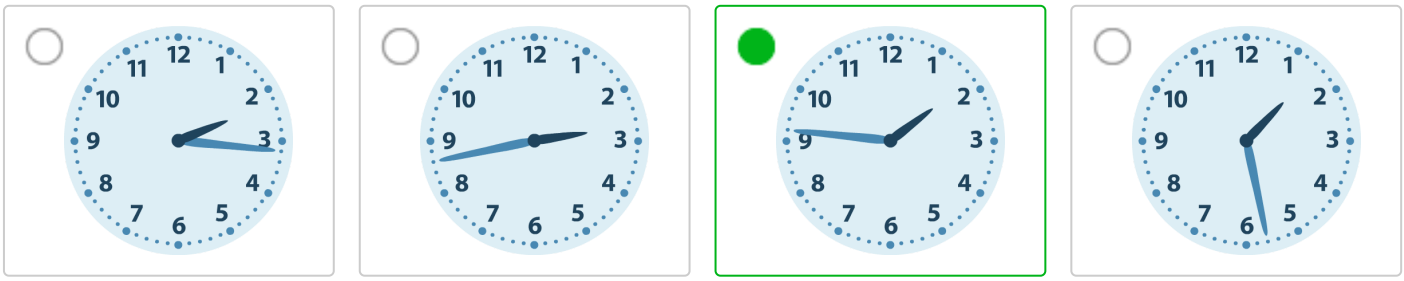

Welche Uhr zeigt 1:46?

2.

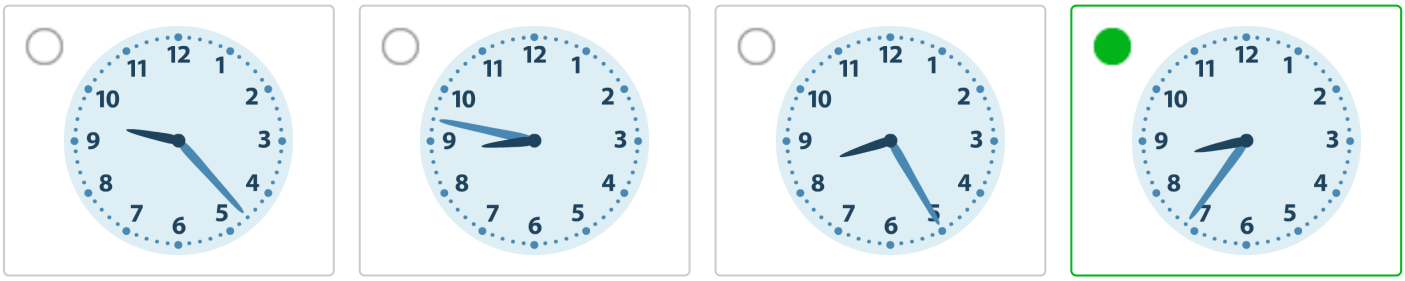

Welche Uhr zeigt 8:36?

3.

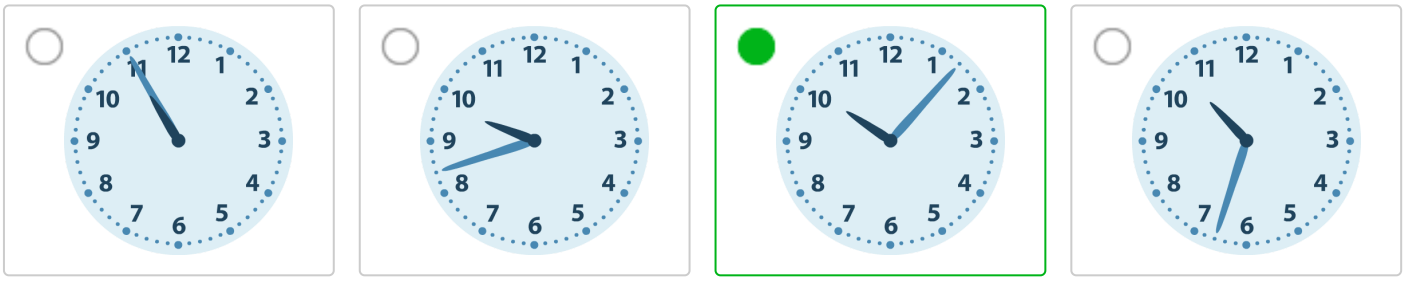

Welche Uhr zeigt 10:07?

4.

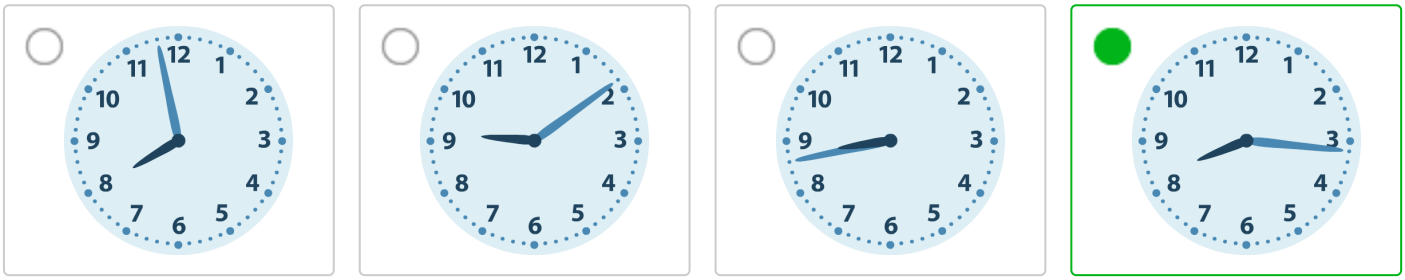

Welche Uhr zeigt 8:16?