Welche Uhr gehört zur digitalen Uhrzeit (5 und 10 Minuten)?

Uhrzeit

Aufgabe 1

1.

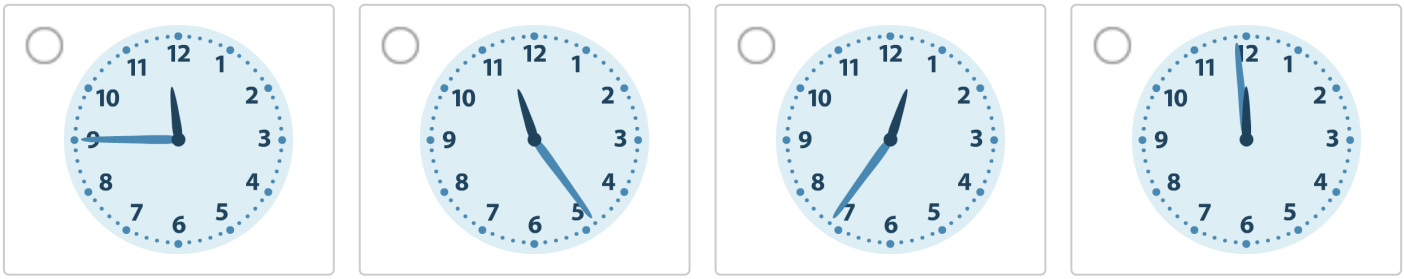

Welche Uhr zeigt 11:45?

2.

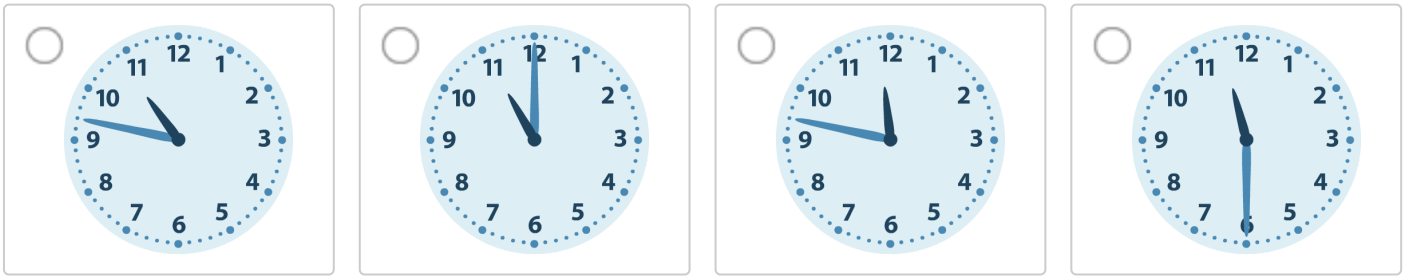

Welche Uhr zeigt 11:00?

3.

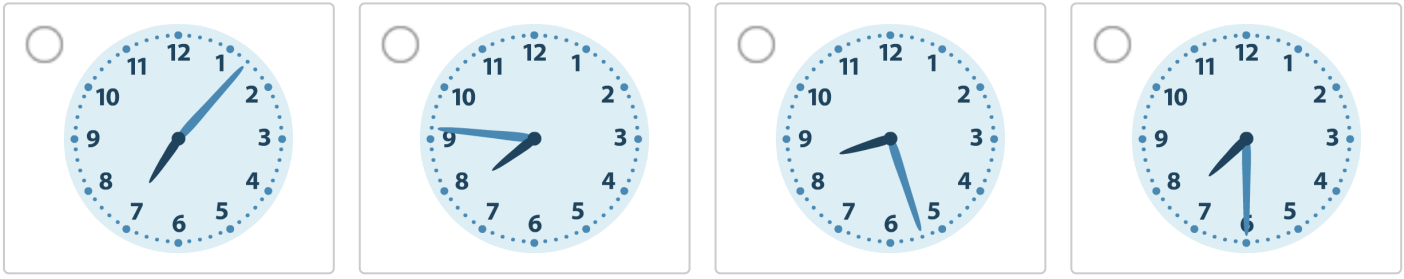

Welche Uhr zeigt 7:30?

4.

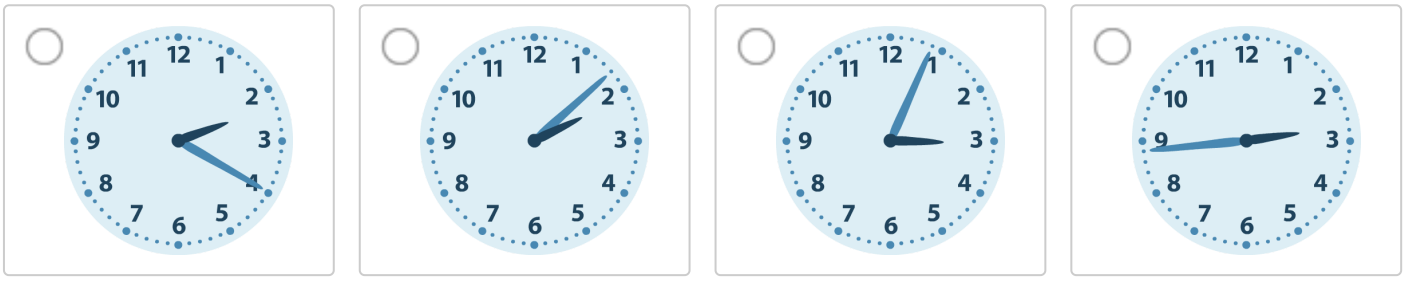

Welche Uhr zeigt 2:20?

Welche Uhr gehört zur digitalen Uhrzeit (5 und 10 Minuten)? | ANTWORTEN

Uhrzeit

Aufgabe 1

1.

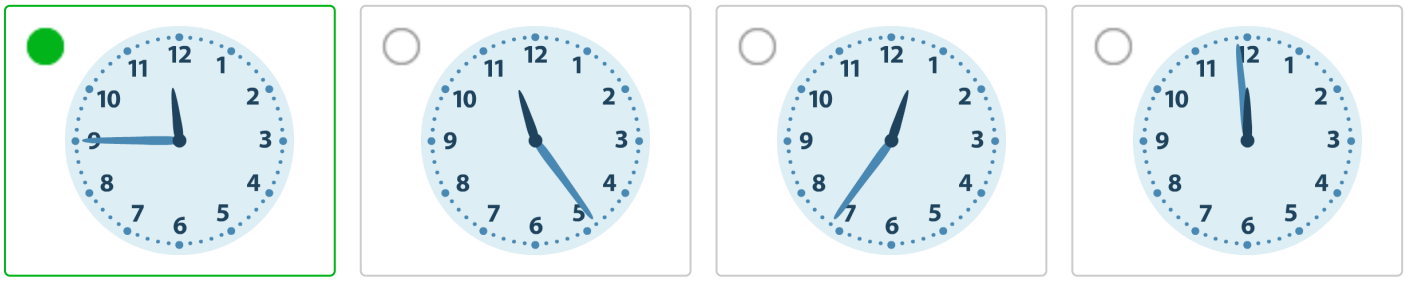

Welche Uhr zeigt 11:45?

2.

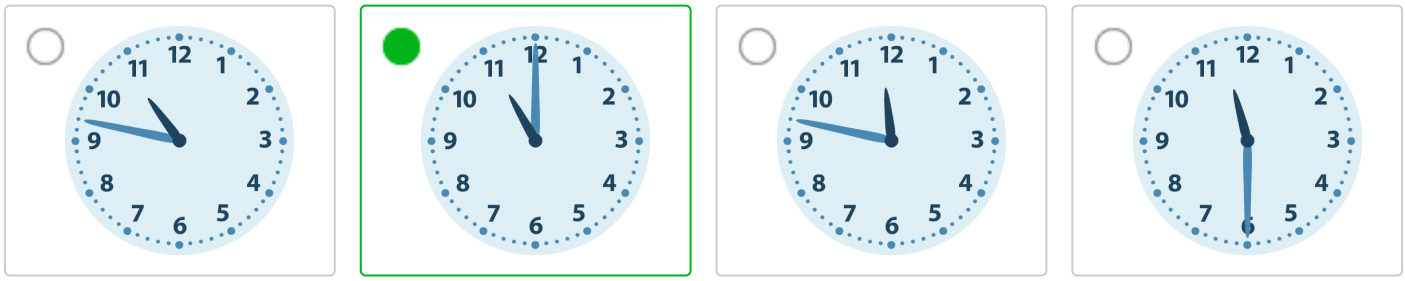

Welche Uhr zeigt 11:00?

3.

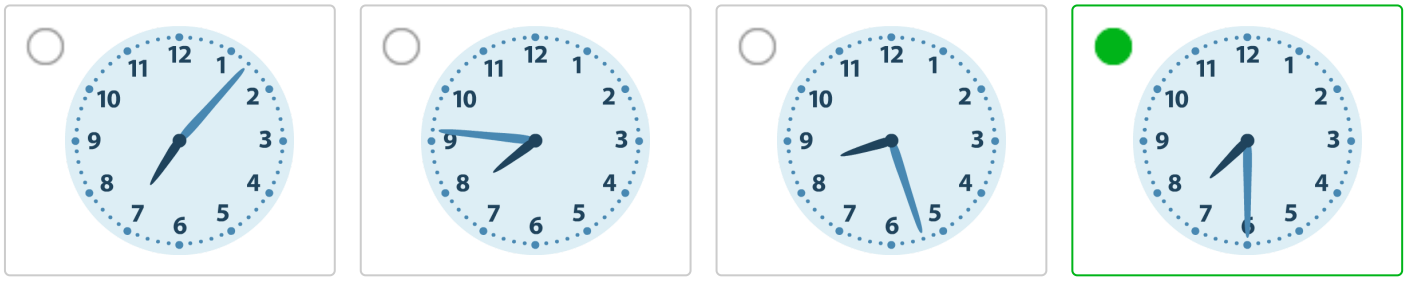

Welche Uhr zeigt 7:30?

4.

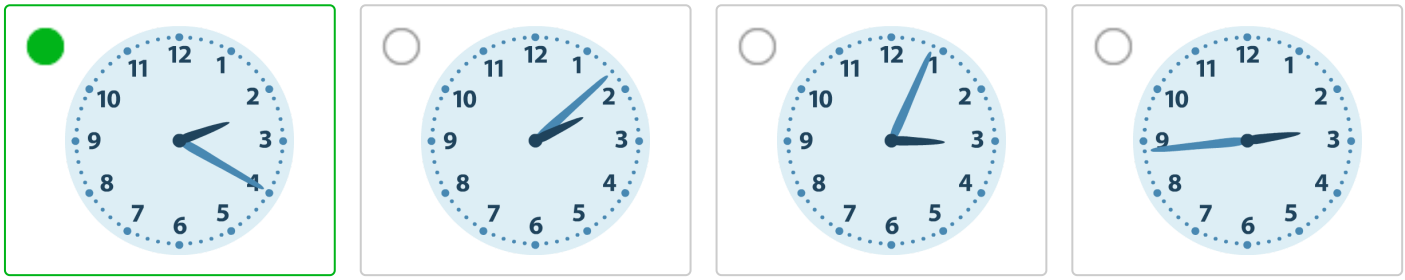

Welche Uhr zeigt 2:20?