Welche Uhr gehört zur digitalen Uhrzeit (Minuten)?

Uhrzeit

Aufgabe 1

1.

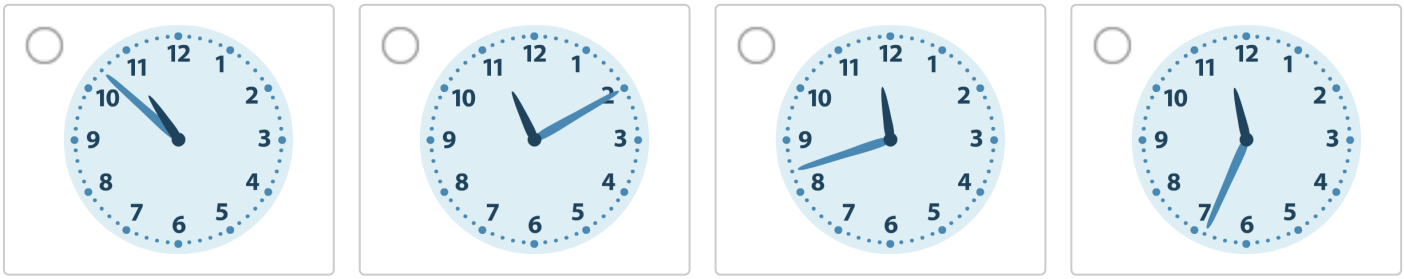

Welche Uhr zeigt 11:10?

2.

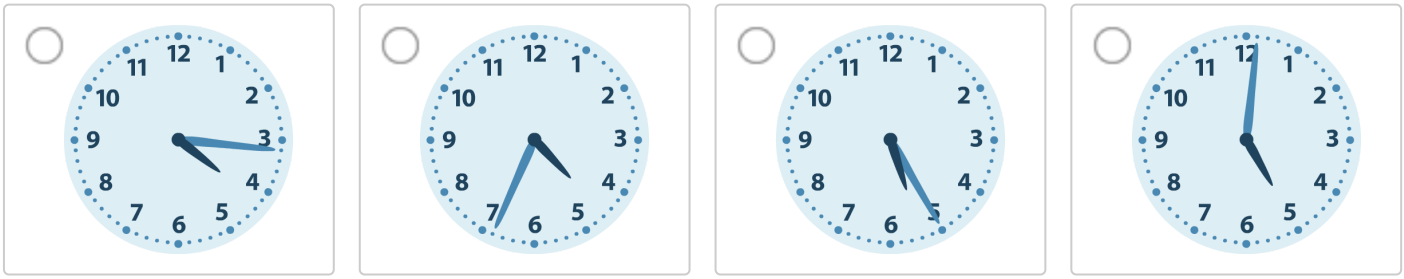

Welche Uhr zeigt 4:34?

3.

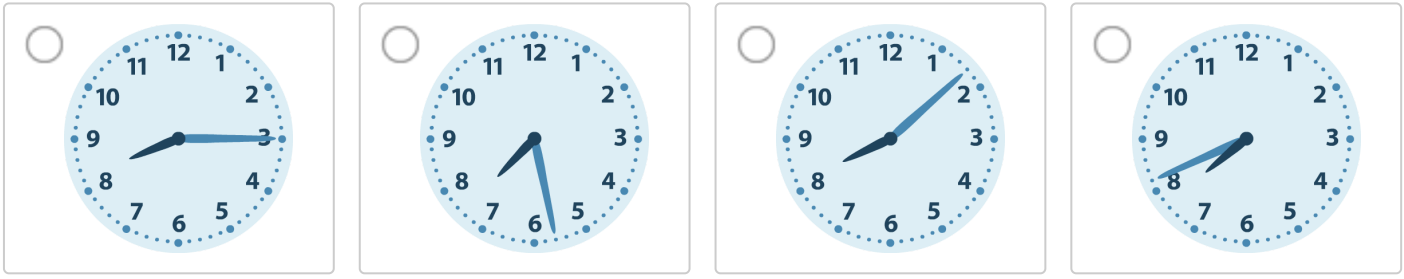

Welche Uhr zeigt 7:41?

4.

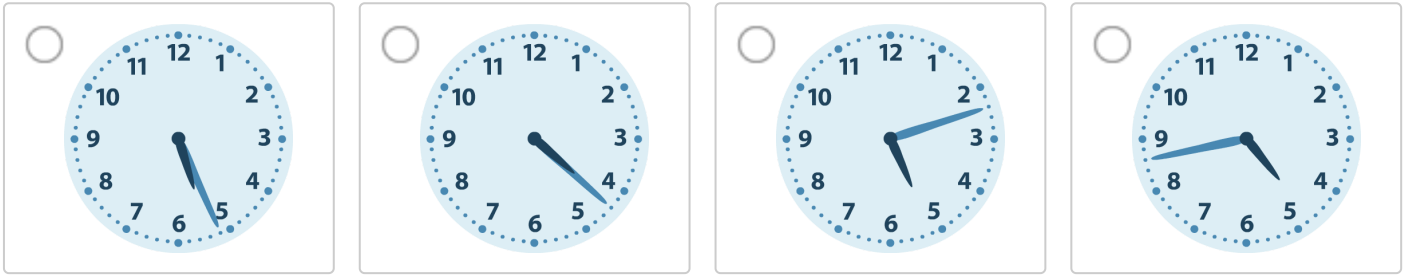

Welche Uhr zeigt 4:43?

Aufgabe 1

1.

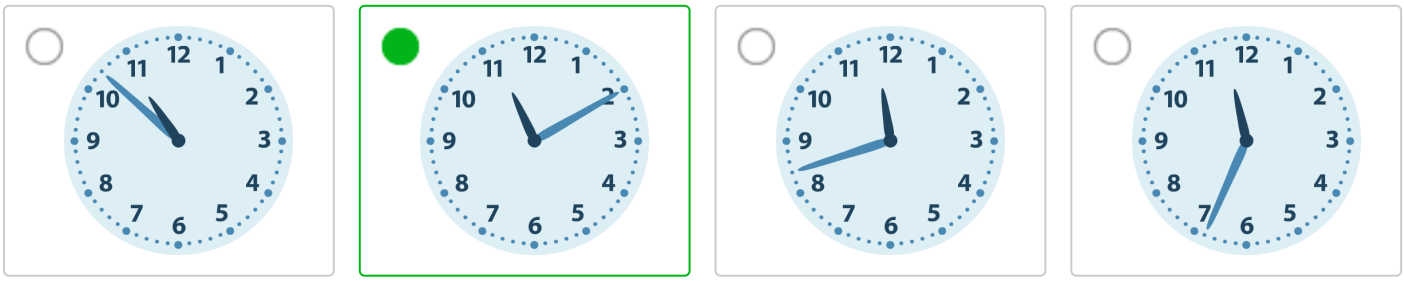

Welche Uhr zeigt 11:10?

2.

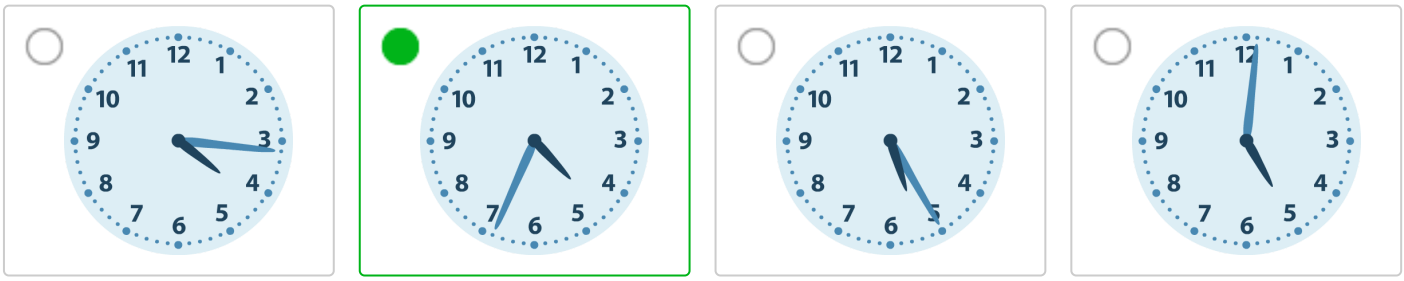

Welche Uhr zeigt 4:34?

3.

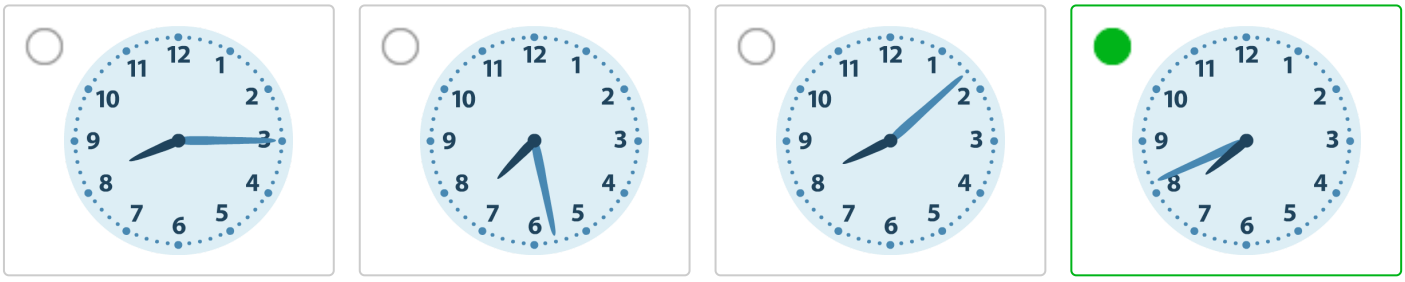

Welche Uhr zeigt 7:41?

4.

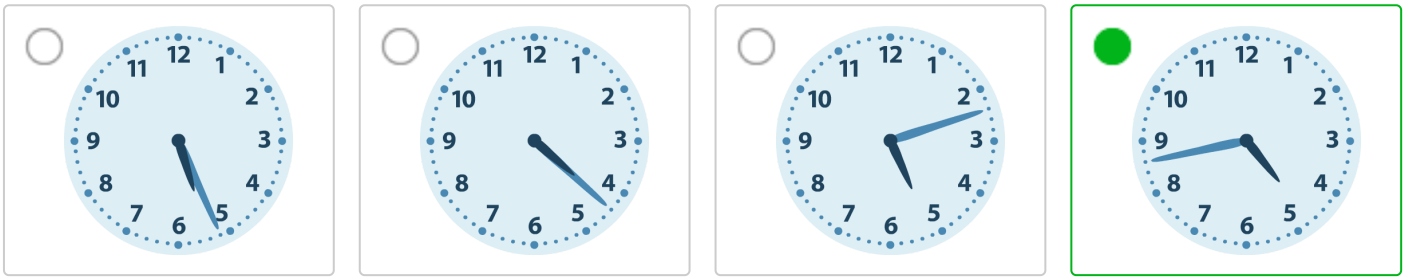

Welche Uhr zeigt 4:43?