Welche Uhr gehört zur digitalen Uhrzeit (Minuten)?

Uhrzeit

Aufgabe 1

1.

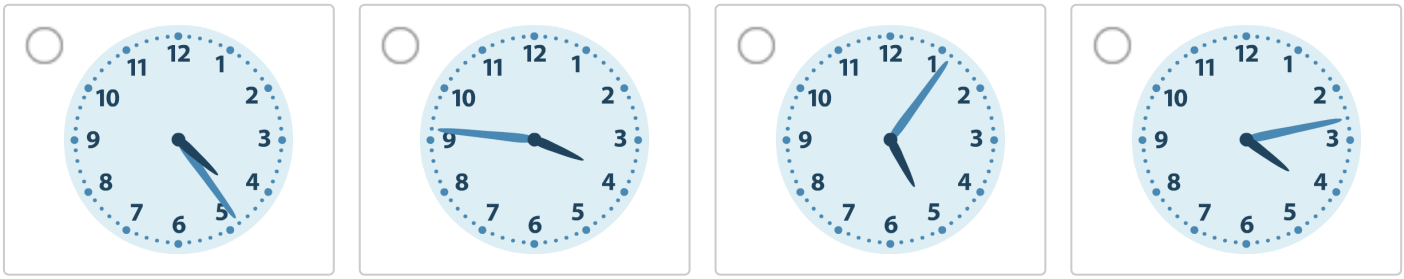

Welche Uhr zeigt 4:13?

2.

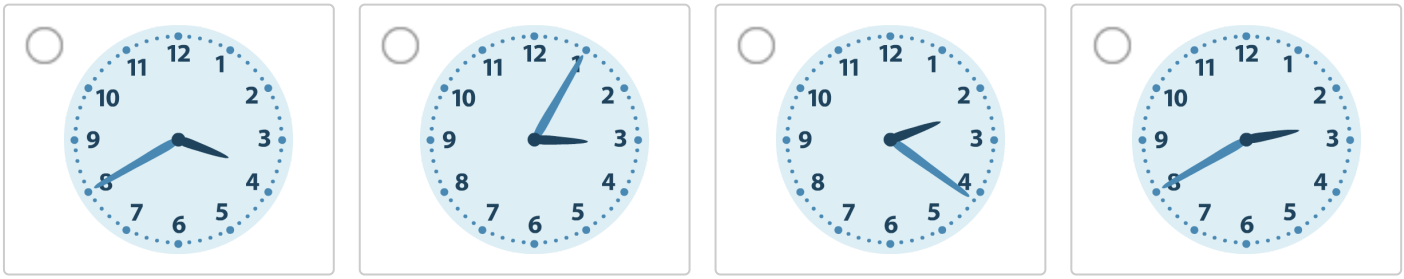

Welche Uhr zeigt 2:40?

3.

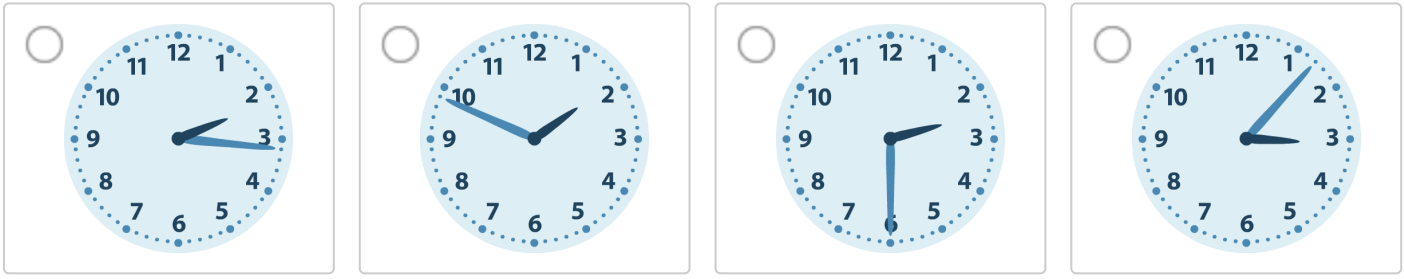

Welche Uhr zeigt 2:16?

4.

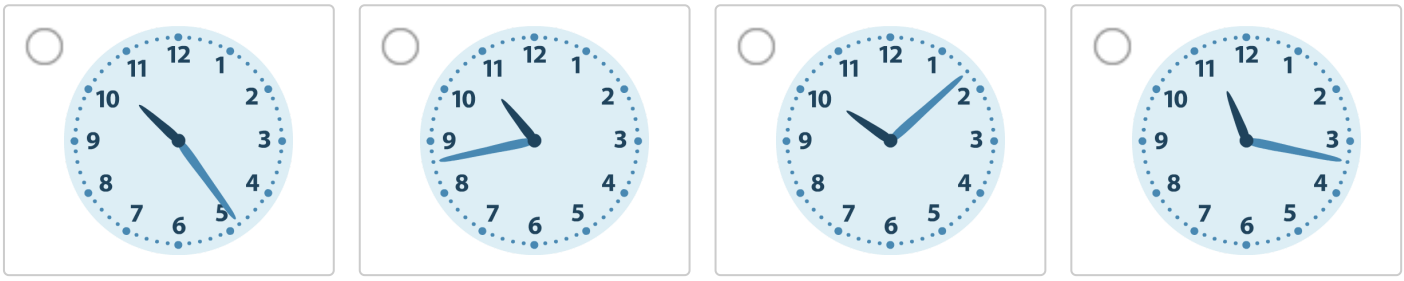

Welche Uhr zeigt 10:24?

Aufgabe 1

1.

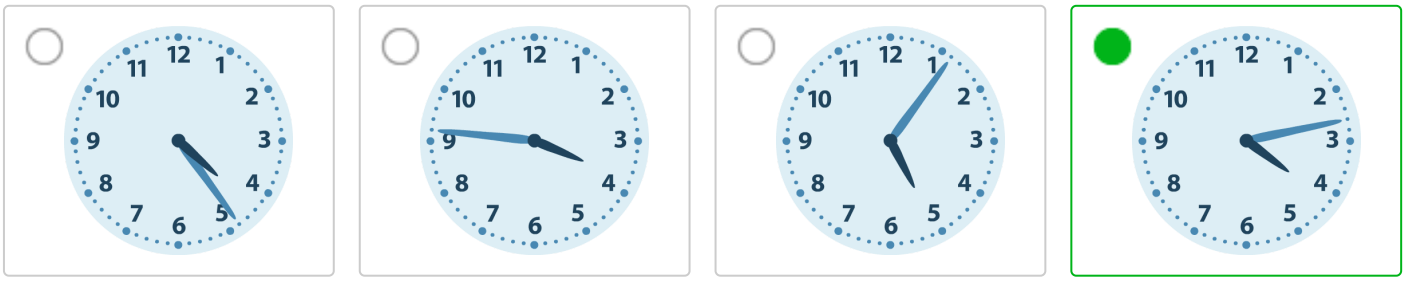

Welche Uhr zeigt 4:13?

2.

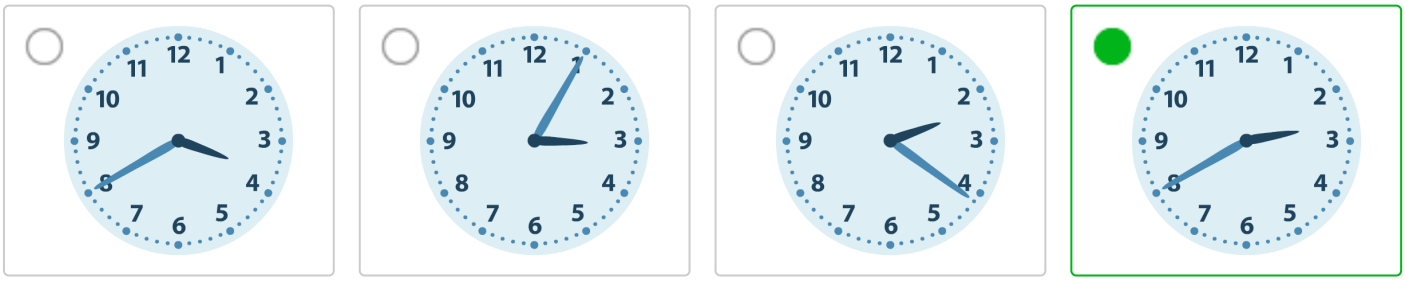

Welche Uhr zeigt 2:40?

3.

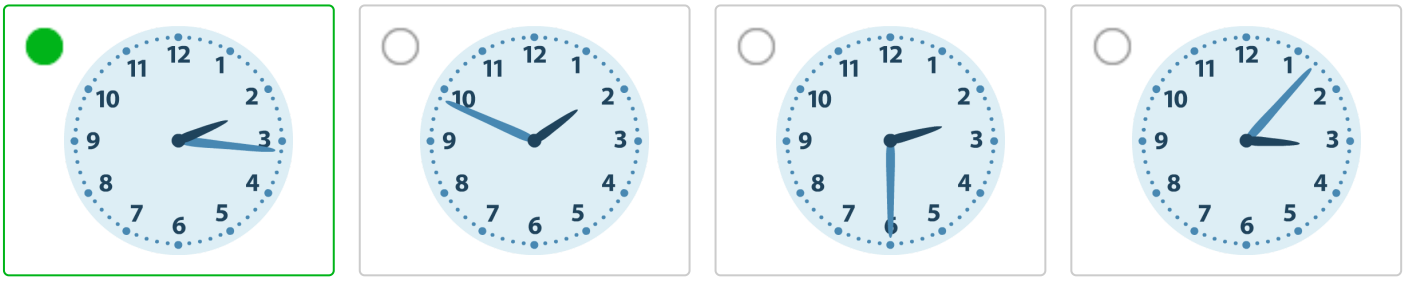

Welche Uhr zeigt 2:16?

4.

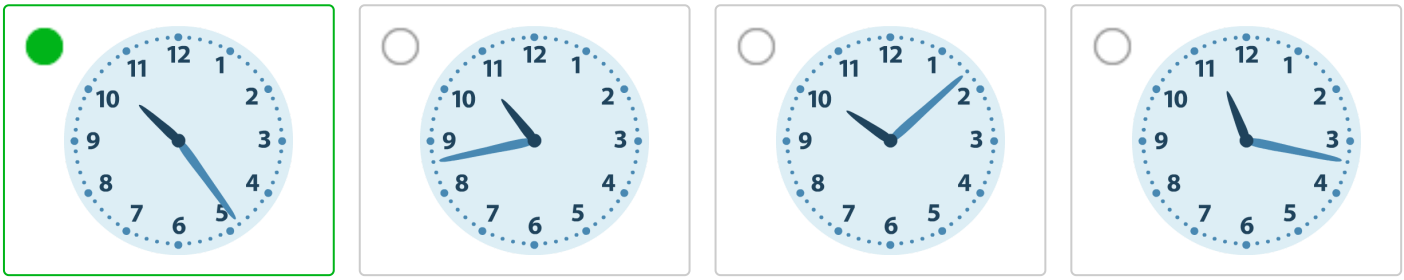

Welche Uhr zeigt 10:24?